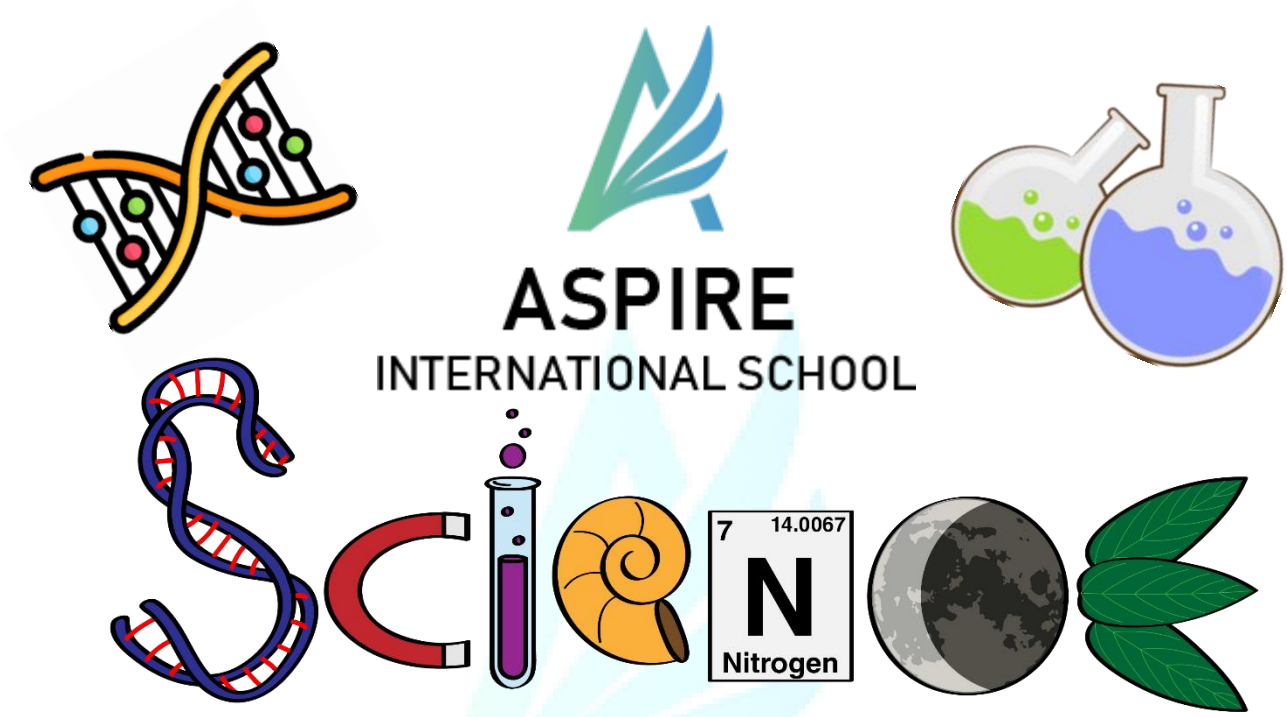

Science Department

2023/2024

Year 2

Term 3, Week 3

ASPIRE
INTERNATIONAL SCHOOL

Name: …….

Class: ……

Choose the correct answer:

1. Never touch dirty or ---------- electrical appliances. (damaged- painted)
2. Broken ---------- can burn your skin and hurt your eyes. (windows - cells)
3. Electricity can move through ----------. (water- wood)
4. We use electricity appliances to cool or ----------things up.
   (heat- plant)
5. Mains electricity can be ----------. (amazing- dangerous)
6. Cells appliances are machines that use electricity through ----------.
   (batteries- plugs)
7. A cell is often called a ----------. (wire- battery)
8. Electricity moves through the ---------- part of a wire. (metal- plastic)
9. The metal should be covered by ---------- to protect you. (plastic- metal)

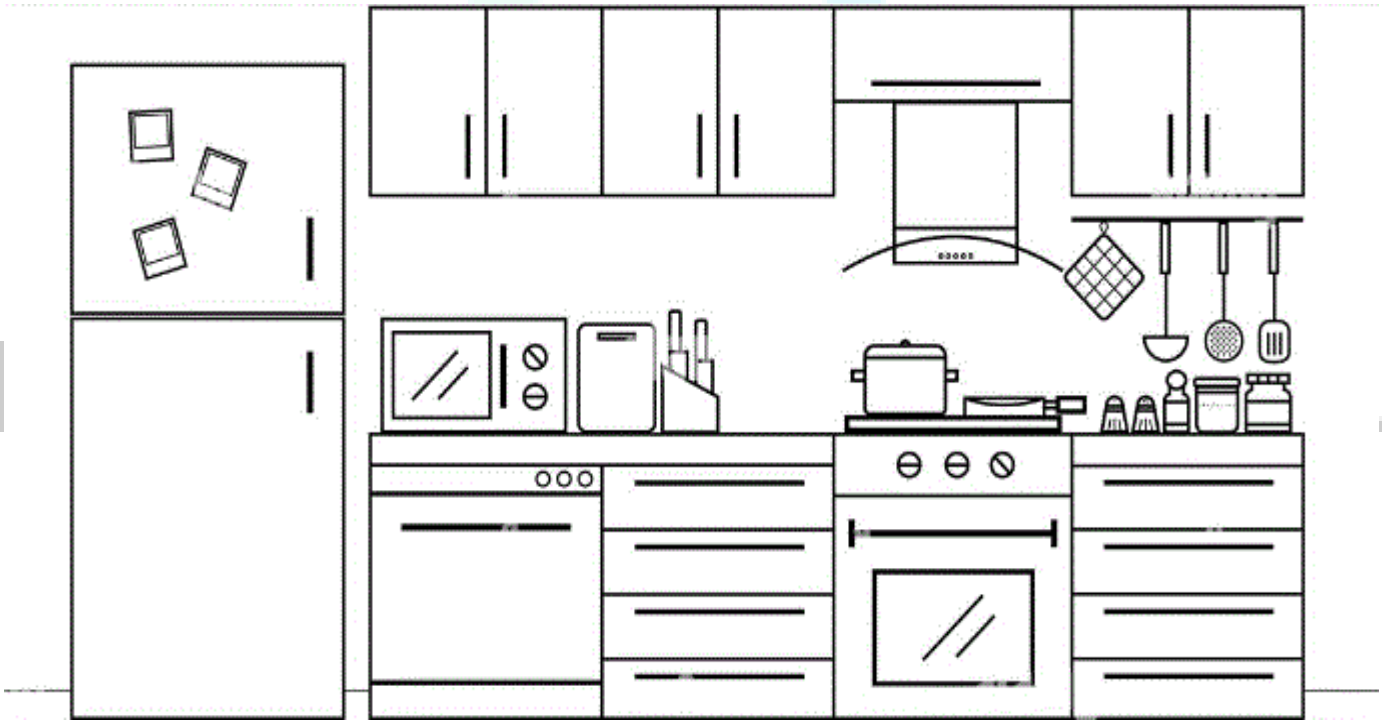

<u>Draw a circle around things in the picture that use electricity:</u>

Tick (√) at the mishandling of electrical appliances.

1.

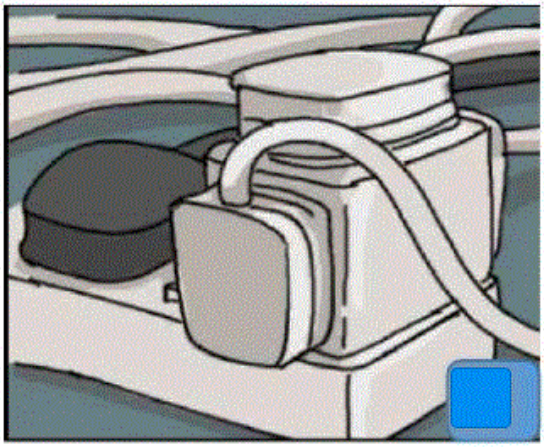

2.

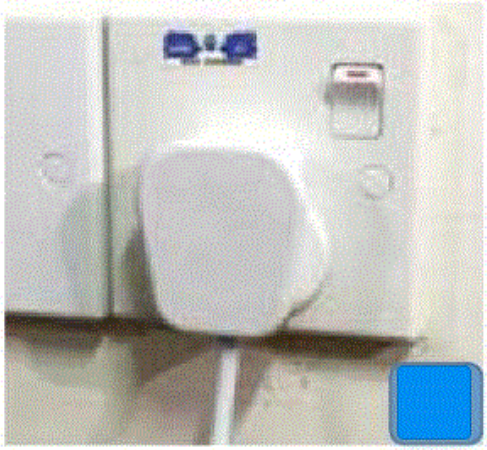

3.

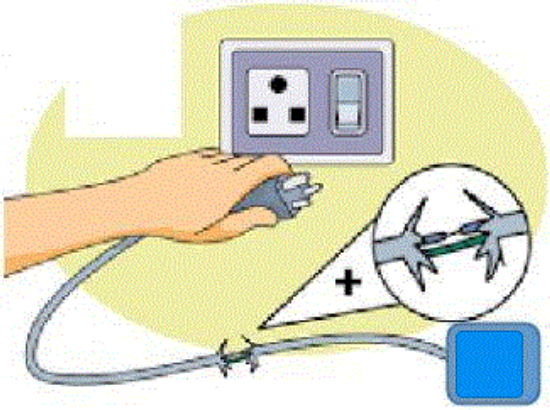

4.

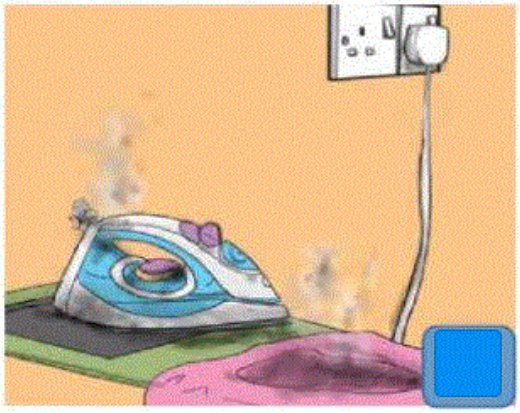

5.

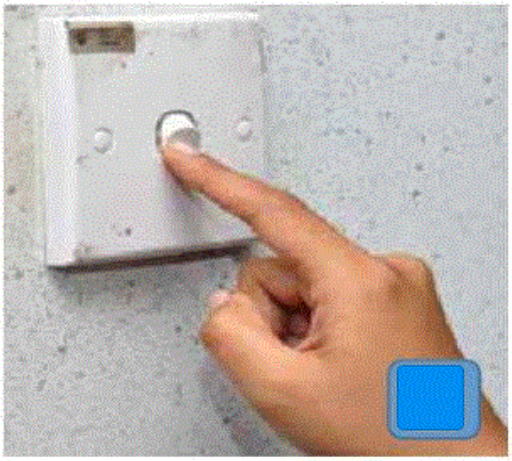

6.

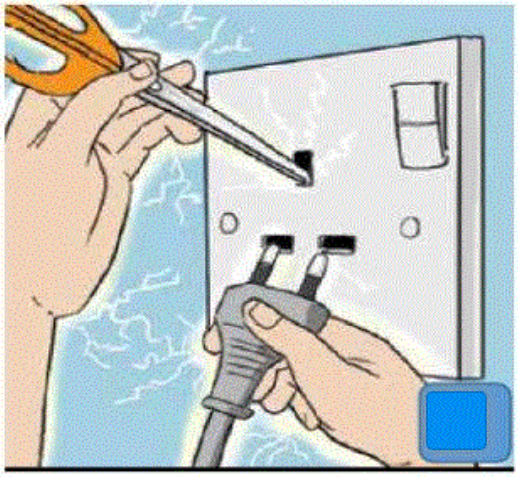

7.

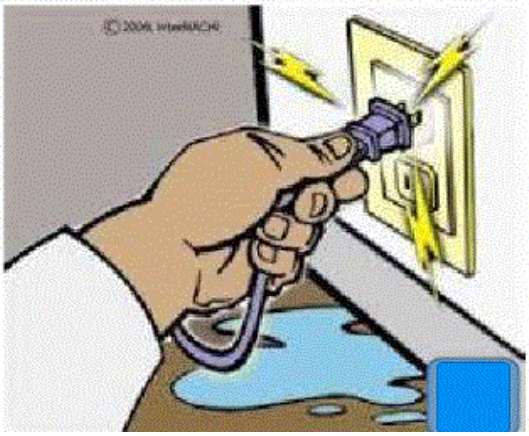

8.

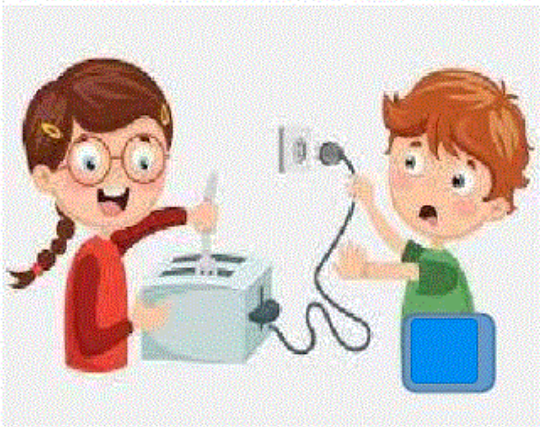