

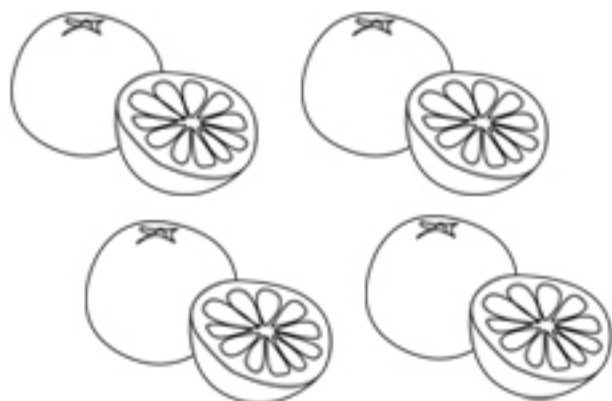








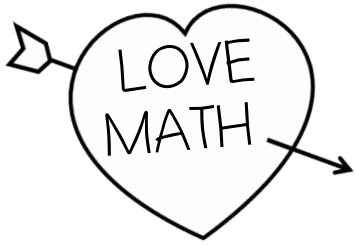


Name: _____

Greater Than / Less Than

Compare the groups in each row and write the correct sign in the middle.





Missing Numbers

1 to 30

Write the numbers.


1				
	7			10
11		13		
		18	19	
	22	23		
26				30

Name _____

NAME: _____

SKIP COUNT BY 10s


Use the rockets to count by 10.











How Did You Do? 😊 😐 ☹️






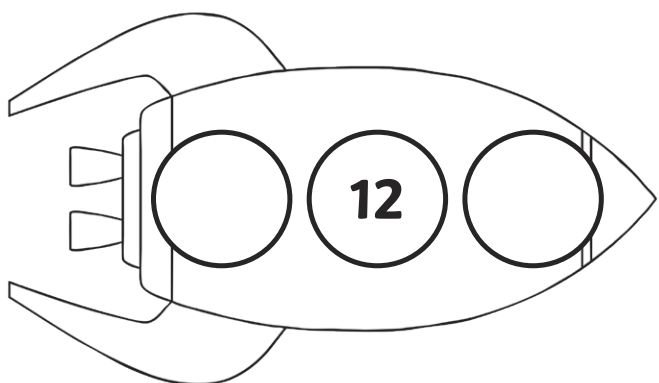

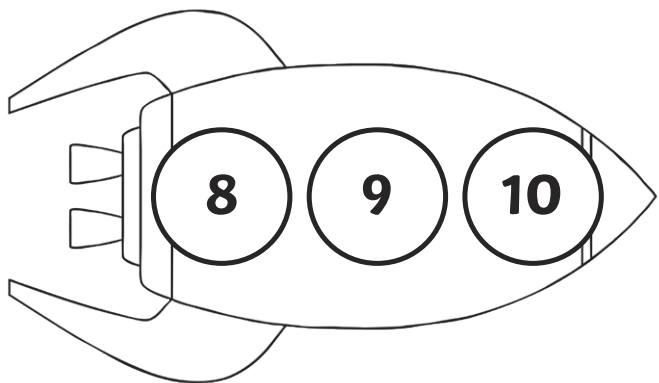
Color by Addition Worksheet

Name _____



2 =  red	3 =  pink	4 =  blue
5 =  orange	6 =  green	7 =  yellow
8 =  brown	9 =  purple	

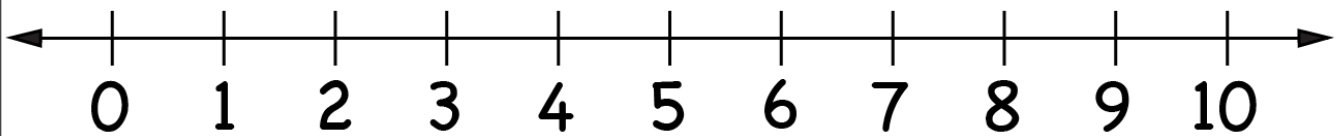
Write the numbers that come before and after.



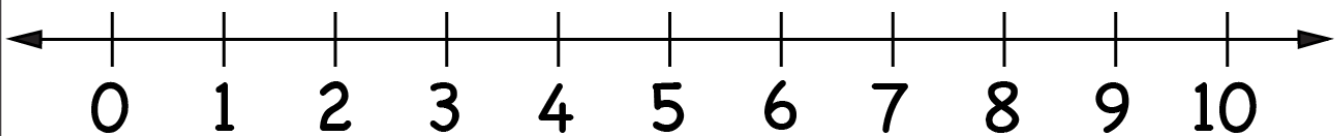
Number Line Addition



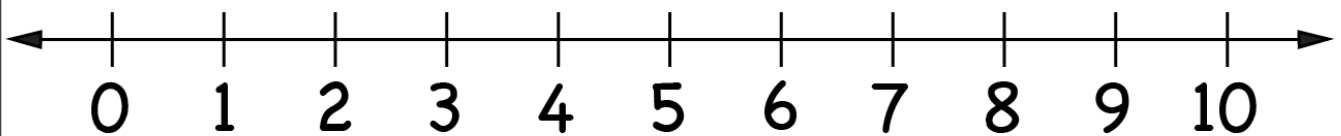
$$8 + 1 = \square$$



$$5 + 4 = \square$$



$$3 + 5 = \square$$



$$2 + 7 = \square$$