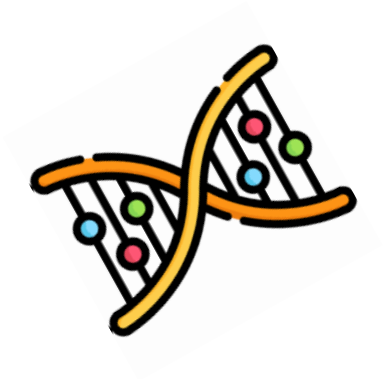

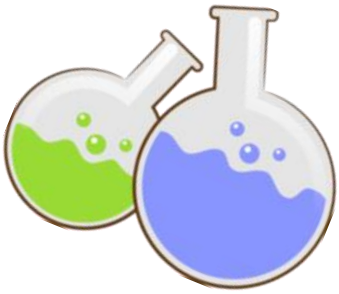

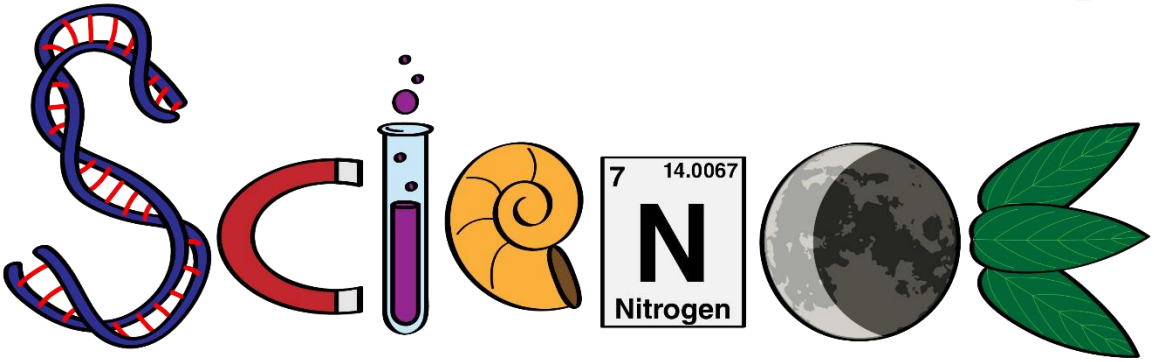

Science Department

2023/2024

Year 1

Term 2

Revision Pack

Name: …….

Class: ……

Question 1:

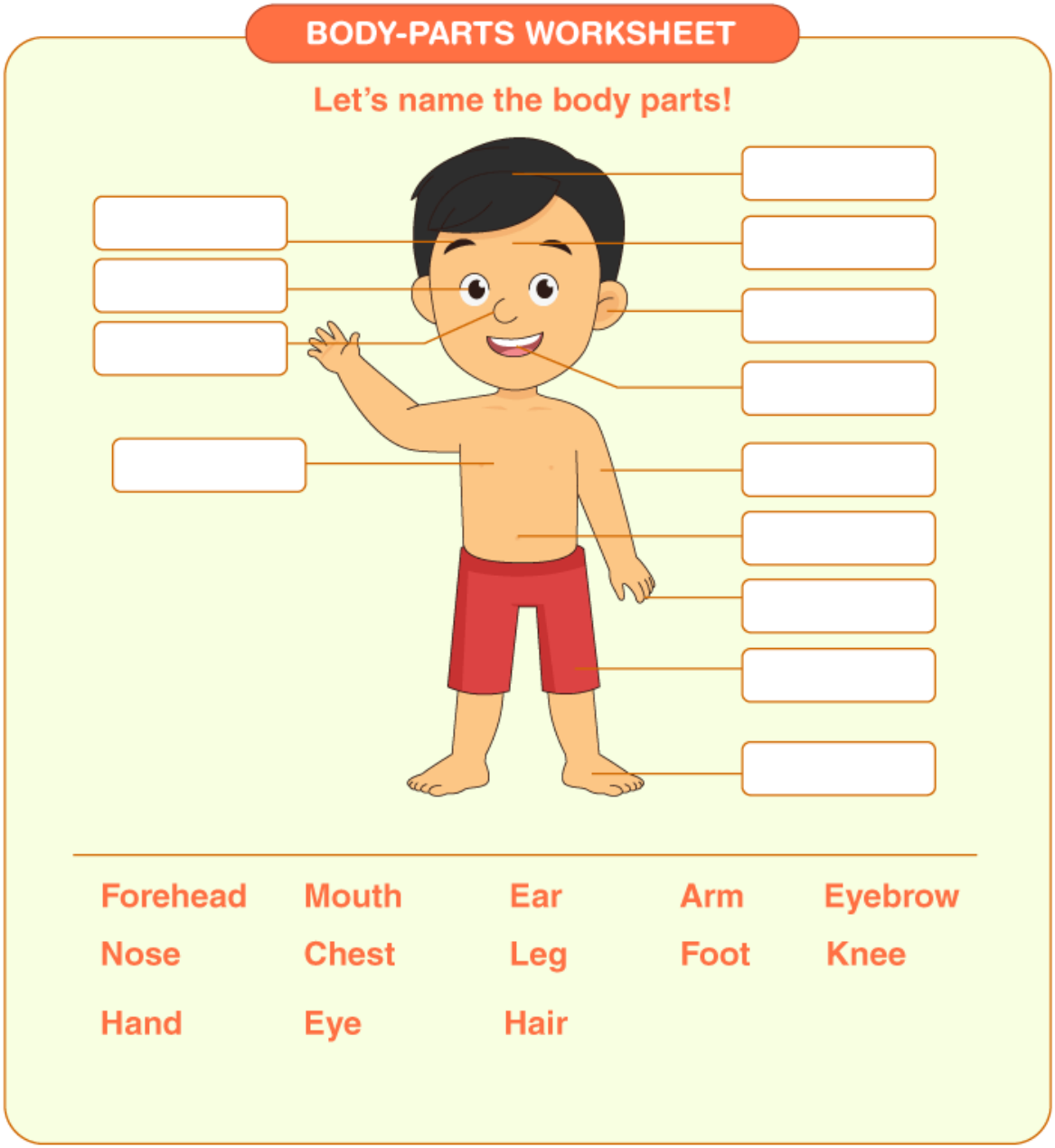

Body Parts:

b) These children are comparing their feet.

Amna	Bill	Arun	Fen
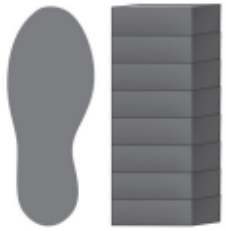	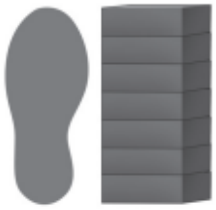	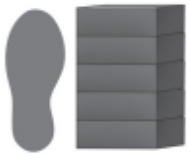	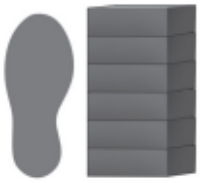
Example: 8 bricks	__ bricks	__ bricks	__ bricks

Fill in the gaps in the table to show how many bricks for Bill, Arun and Fen.

Who has the longest feet?

Draw a circle around the correct answer.

Amna Bill Arun Fen

Who has the shortest feet?

Draw a circle around the correct answer.

Amna Bill Arun Fen

Question 2:

a)

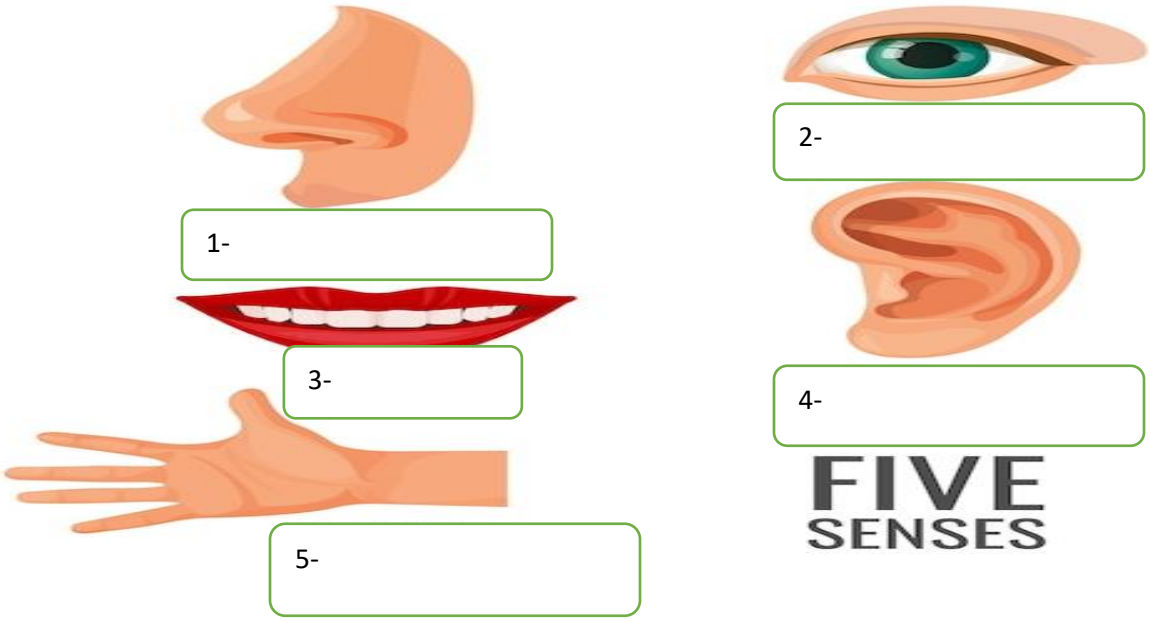

Label the Five senses: (Sight-Hearing-Smell-Touch-Taste)

b)

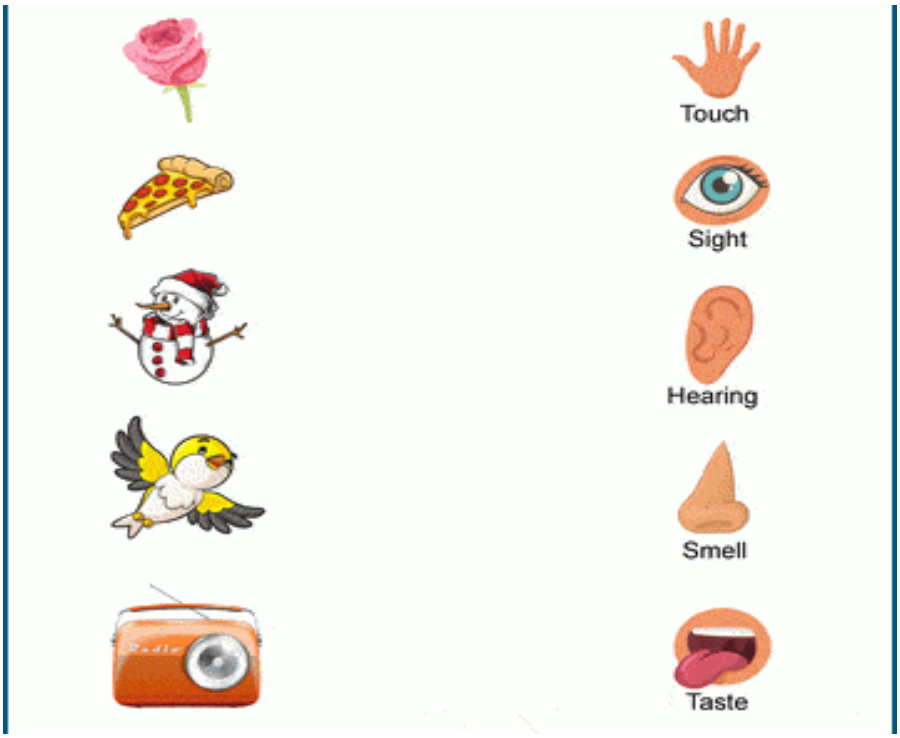

Draw a line that match the sense with the picture:

Question 3:

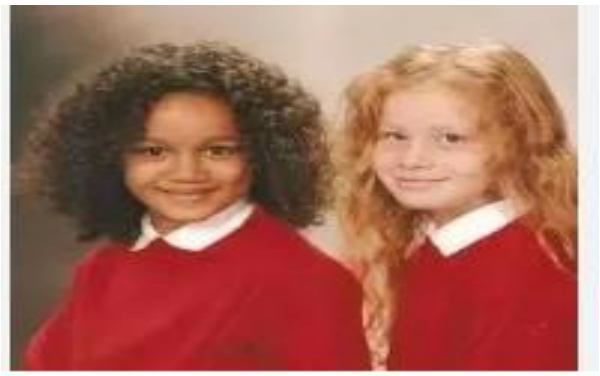

About Similar and different:

- Are these sentences right?
- Circle the right answer.
- They both have arms. Yes No
- They have different skin color. Yes No
- They are a different height. Yes No
- They have similar hair. Yes No
- They both have eyes. Yes No
- They are both boys. Yes No

Question 4:

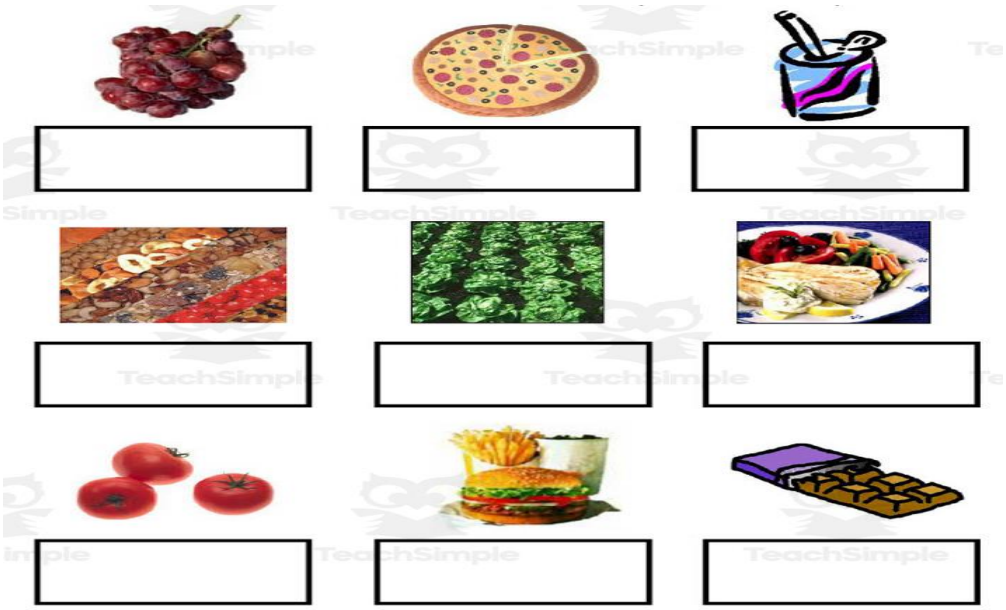

Write down if the food is healthy or unhealthy:

Question 5: Label each kind of motion: (swinging- running- jumping- turning-rotating):

1

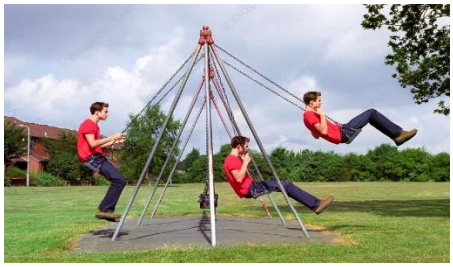

2

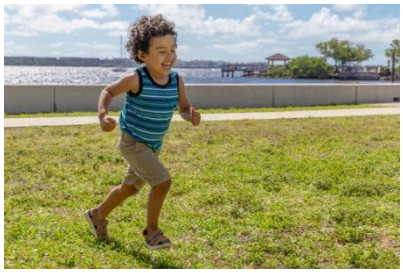

3

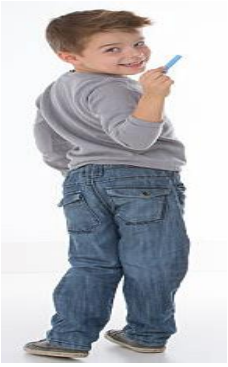

4

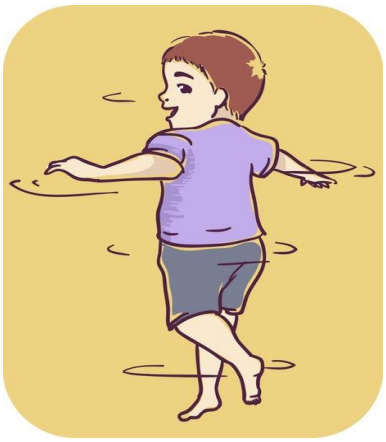

5

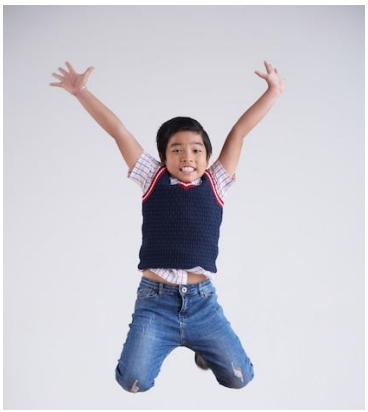

Question 6:

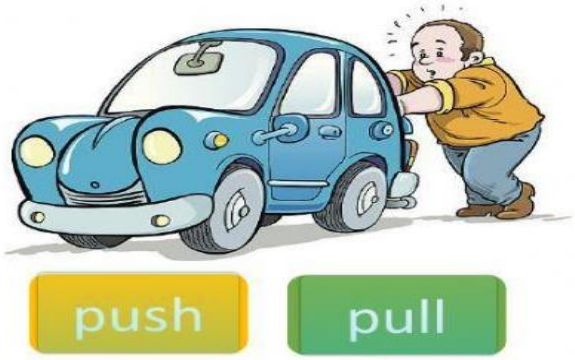

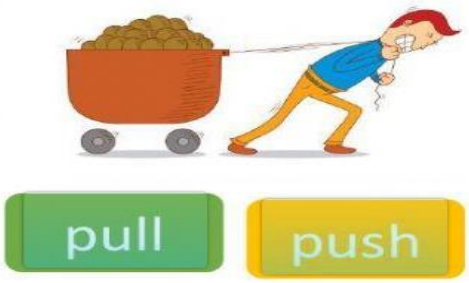

circle the right answer:

Question 7:

Some Objects are moves by hand. Some are moved by electricity

Circle the right answer:

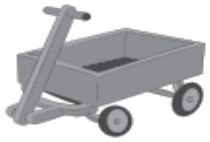	hand / electric	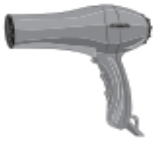	hand / electric
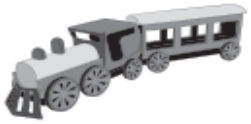	hand / electric	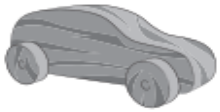	hand / electric

Question 8: Tick the right box:

Objects	Float	Sink
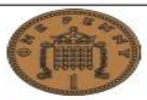 coin		
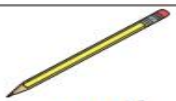 pencil		
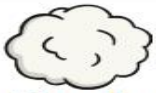 cotton ball		

Question 9: a) Tick the right box:

OBJECTS	MAGNETIC	NON- MAGNETIC
Paper clip		
Building block (LEGO)		
Pencil		

b) Circle the right answer:

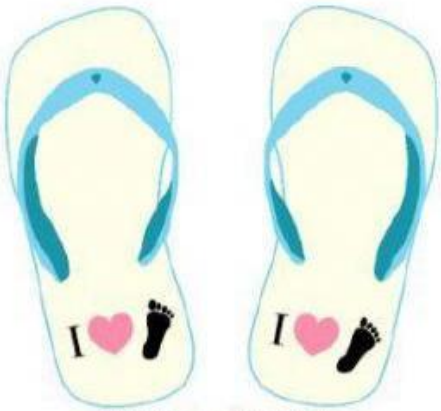

rubber slippers

A	magnetic
A	non-magnetic

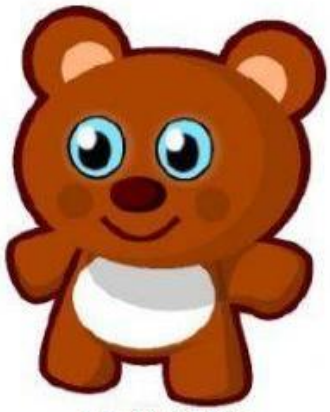

stuffed toy

A	magnetic
A	non-magnetic

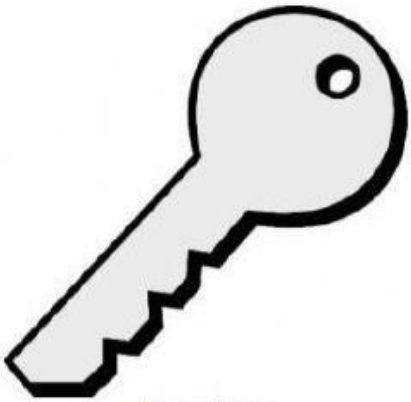

iron key

A	magnetic
A	non-magnetic