ASPIRE
INTERNATIONAL SCHOOL

Aspire International School

KNOW YOUR COINS

Draw lines to match the pictures of the coins to their correct names and values.

COIN	NAME	VALUE		
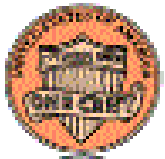	penny	1 cent	=	1¢
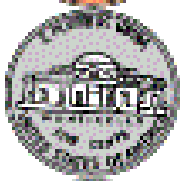	nickel	5 cents	=	5¢
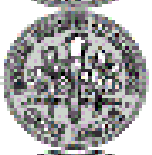	dime	10 cents	=	10¢
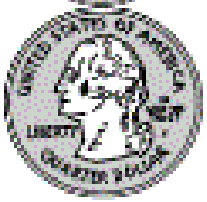	quarter	25 cents	=	25¢

Coin	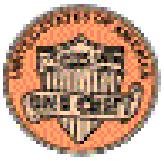	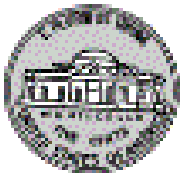	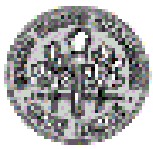	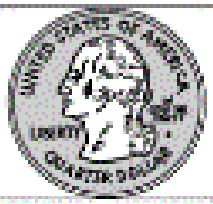
Name	penny	nickel	dime	quarter
Value	1 cent = 1¢	5 cents = 5¢	10 cents = 10¢	25 cents =25¢

ASPIRE
INTERNATIONAL SCHOOL

Aspire International School

KNOW YOUR COINS WORKSHEET

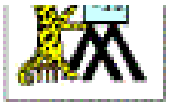

Draw lines to match the pictures of the coins to their correct names and values.

COIN	NAME	VALUE
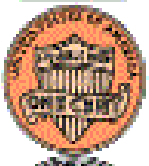	quarter	10 cents
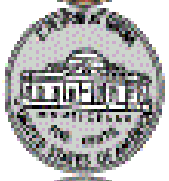	penny	1 cent
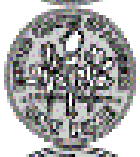	dime	25 cents
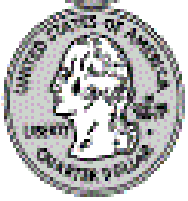	nickel	5 cents

Write the name and value of each coin below.

COIN	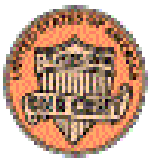	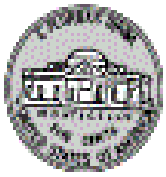	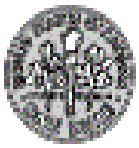	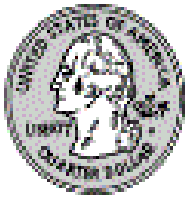
NAME	_____	_____	_____	_____
VALUE	_____	_____	_____	_____

Counting Money (A)

Count and write the value of each set of coins.

23¢	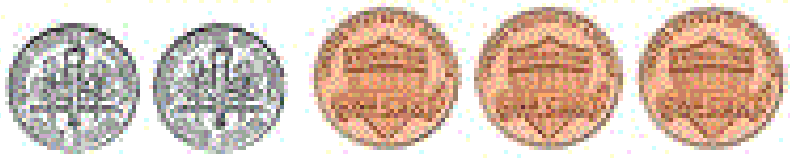
	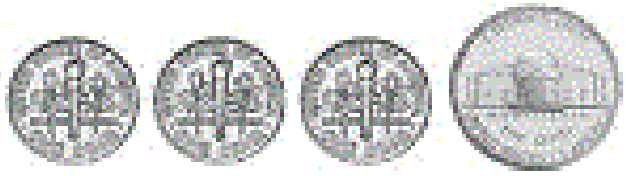
	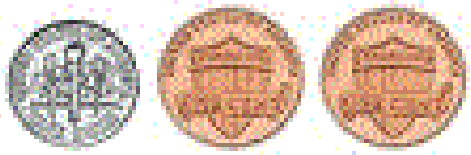
	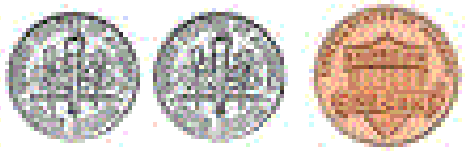
	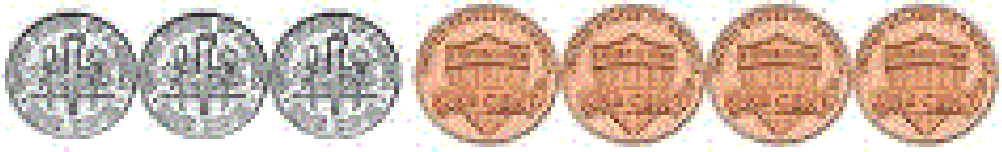

COUNTING DIMES, NICKELS AND PENNIES SHEET 1

Count the dimes, nickels and pennies. Work out the amounts in cents.

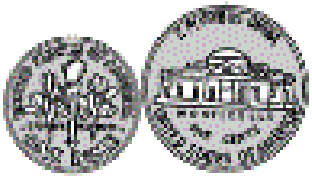

= _____ ¢

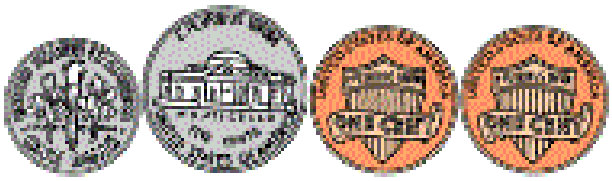

= _____ ¢

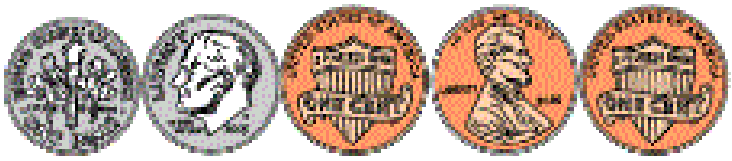

= _____ ¢

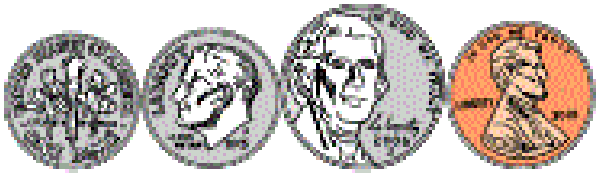

= _____ ¢

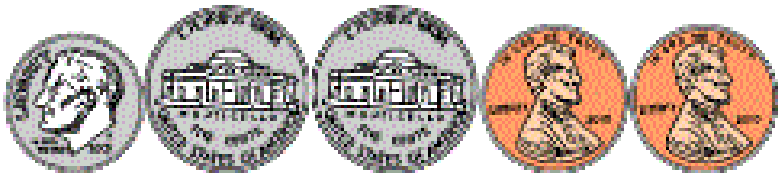

= _____ ¢

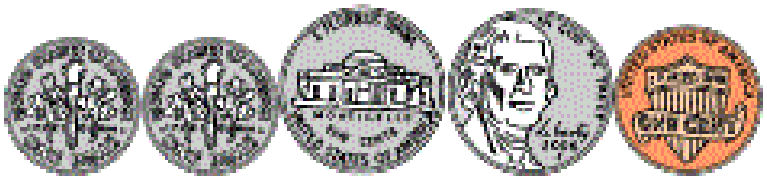

= _____ ¢

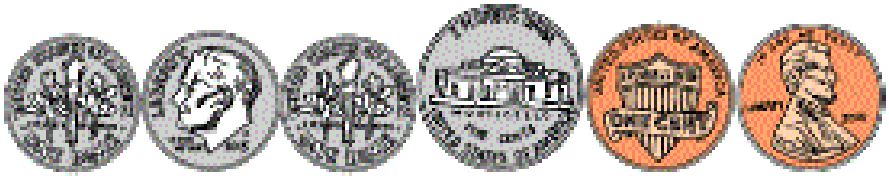

= _____ ¢

US Currency Coins

1.

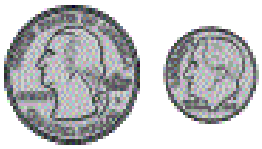

What is the value of the following coin? _____

2.

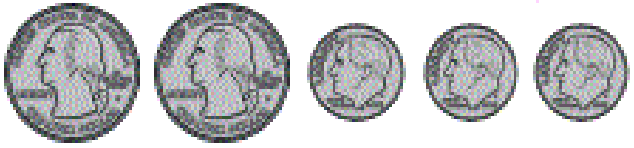

What is the value of the following coins? _____

3.

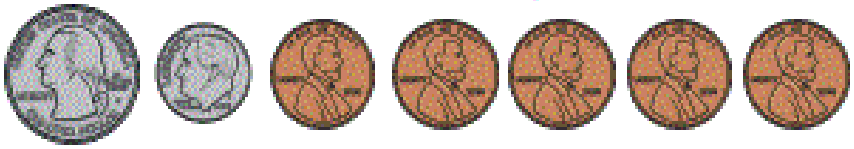

What is the value of the following coins? _____

4.

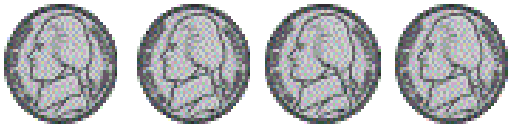

What is the value of the following coins? _____

5.

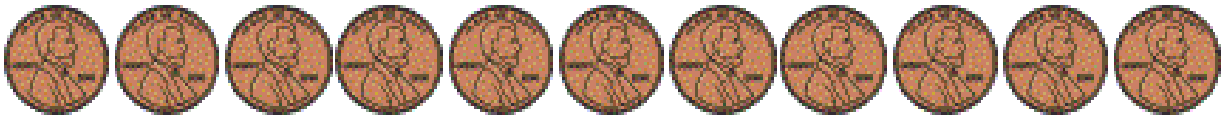

What is the value of the following coins? _____

6.

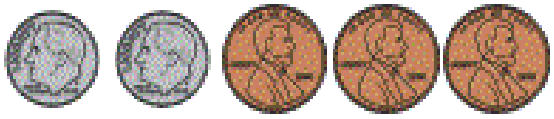

What is the value of the following coins? _____

7.

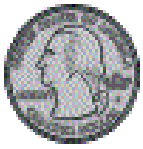

What is the value of the following coins? _____

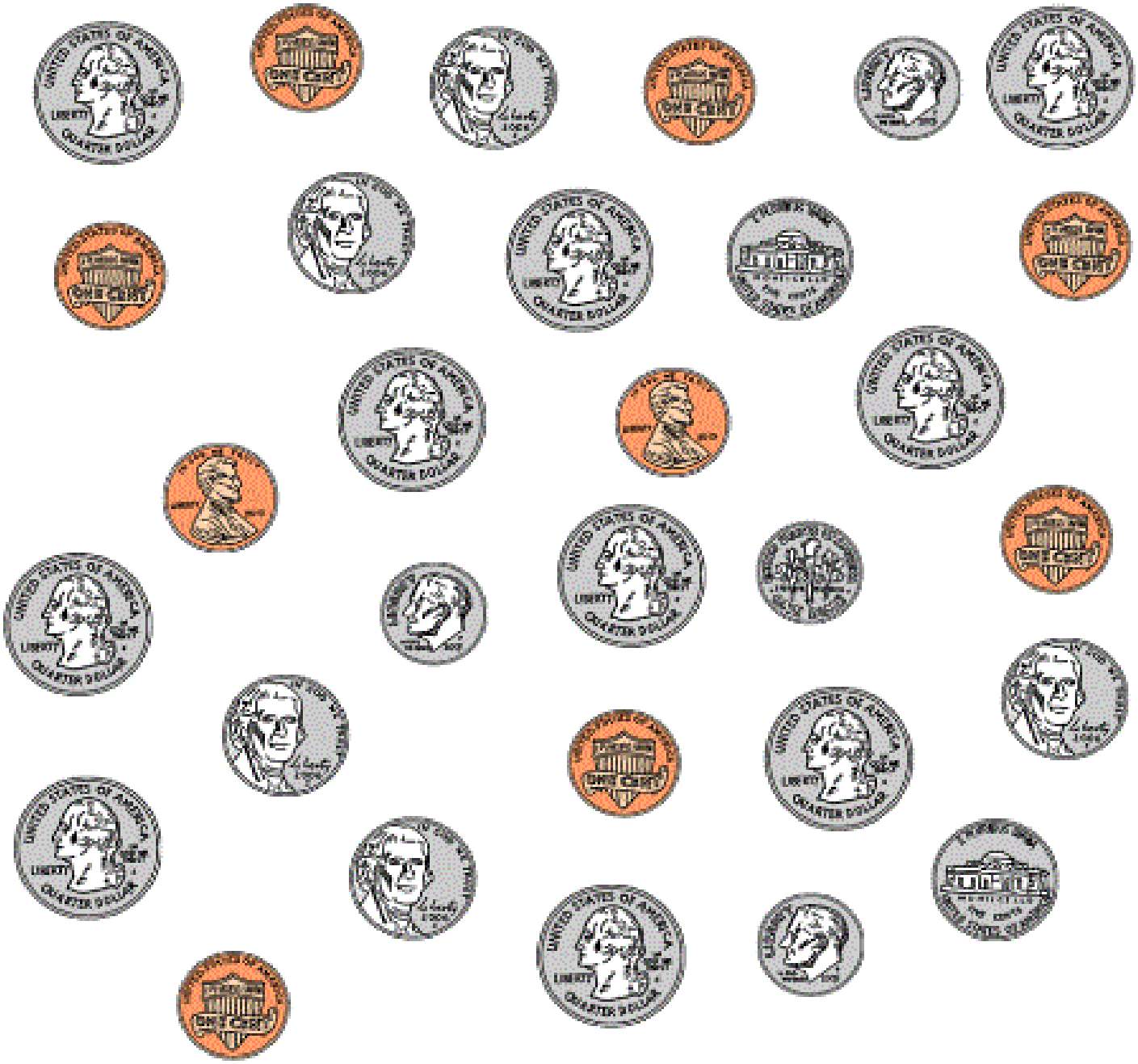

Draw a circle around all the quarters.

How many did you find? _____