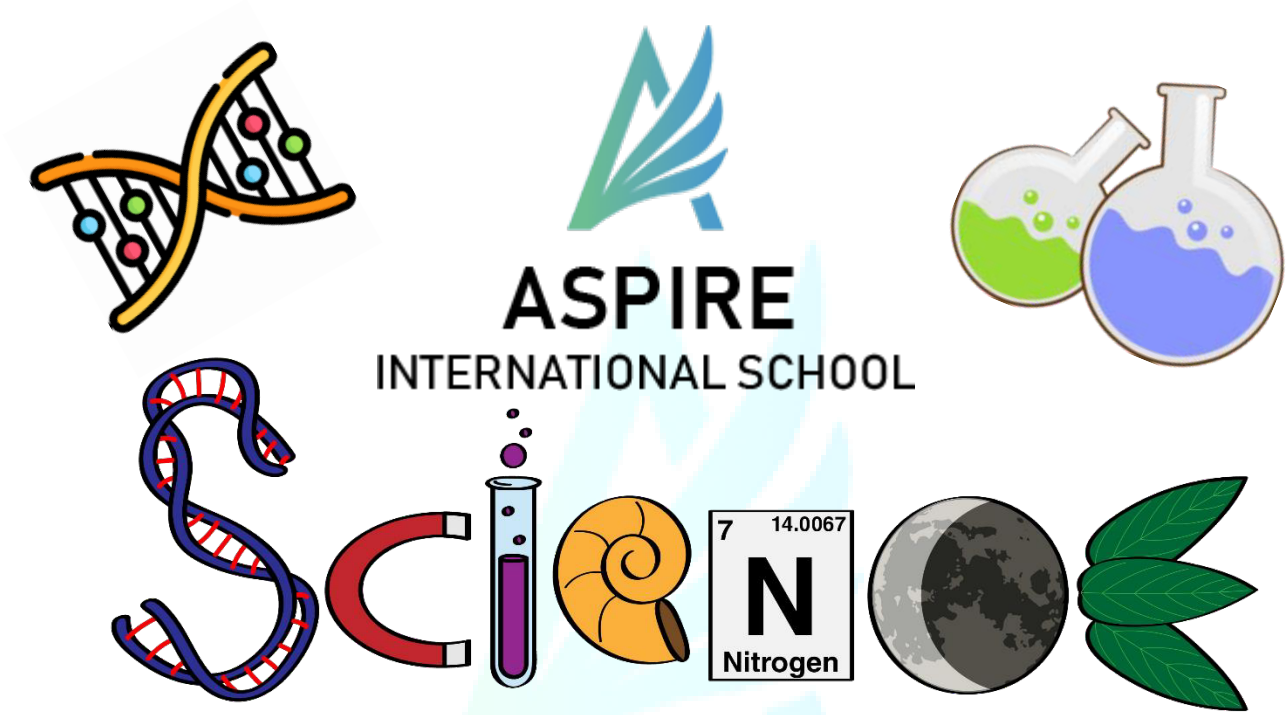

Science Department

2023/2024

Year 1

Term 2, Week 6

ASPIRE
INTERNATIONAL SCHOOL

Name: …….

Class: ……

Question 1

Circle the correct answer.

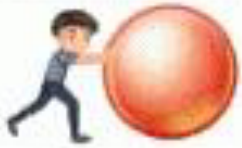	push	pull
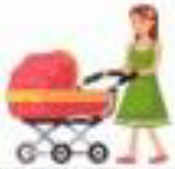	push	pull
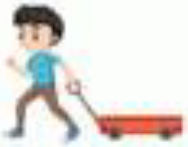	push	pull
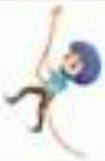	push	pull
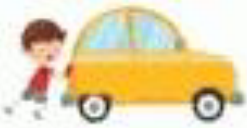	push	pull

Is it easier to push or pull something with a rope?

INTERNATIONAL SCHOOL

Question 2

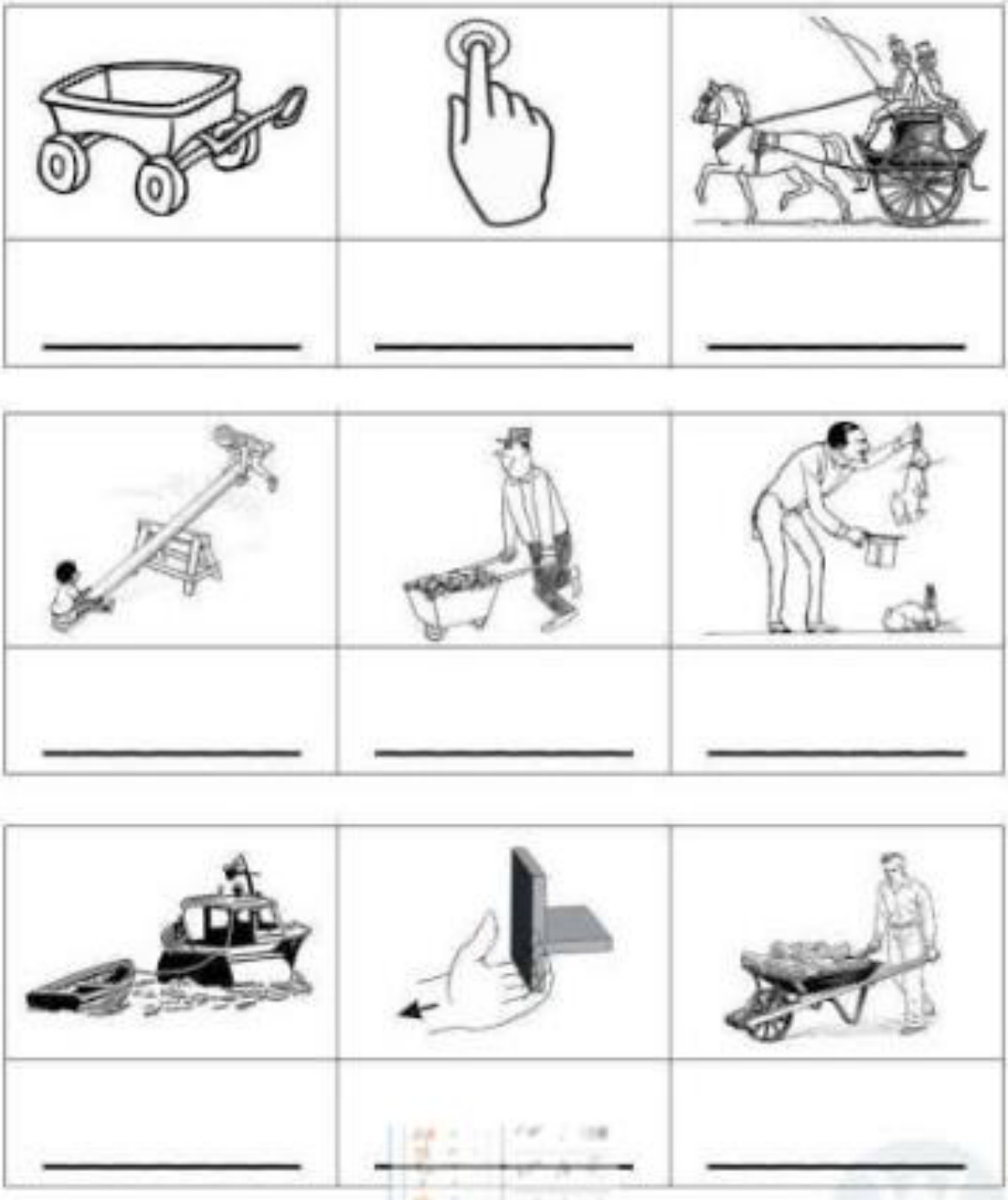

Write push or pull for each picture.