Aspire International School

Name: _____ **Total: [20]**

Class: _____

Question 1 **[7]**

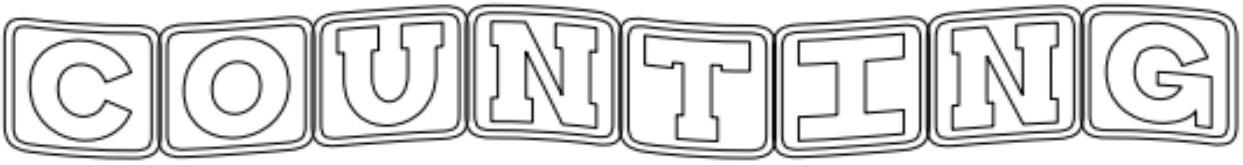

1.

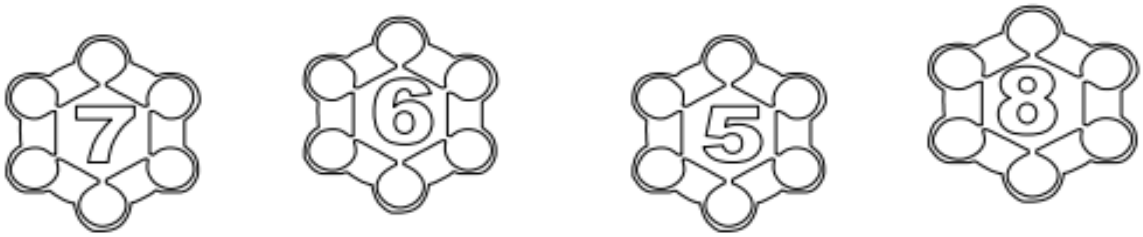

Match.

eight **five** **seven** **six**

2. Fill in the missing number.

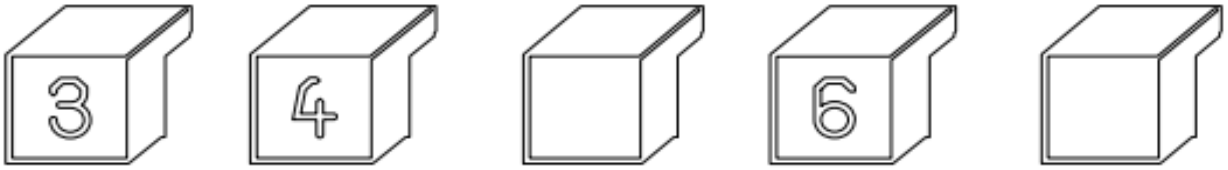

3. Circle nine stars.

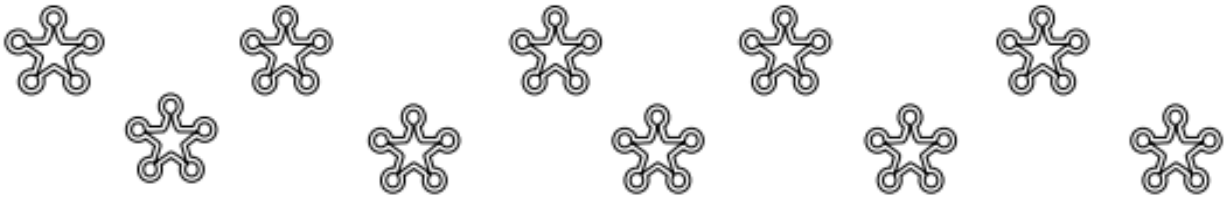

4.

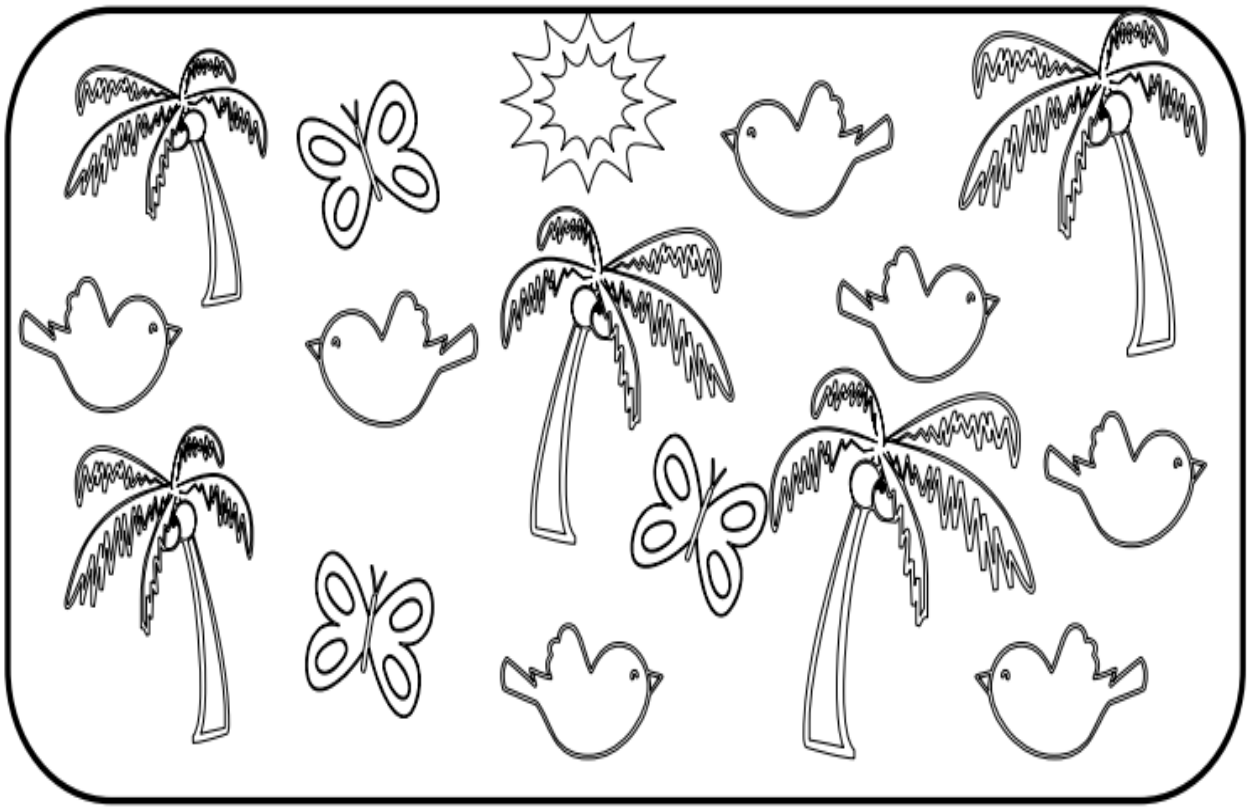

Fill in the blanks with the correct numbers. **[4]**

There are _____ birds.

There are _____ trees.

There are _____ butterflies.

I can see _____ sun.

Question 2 **[5]**

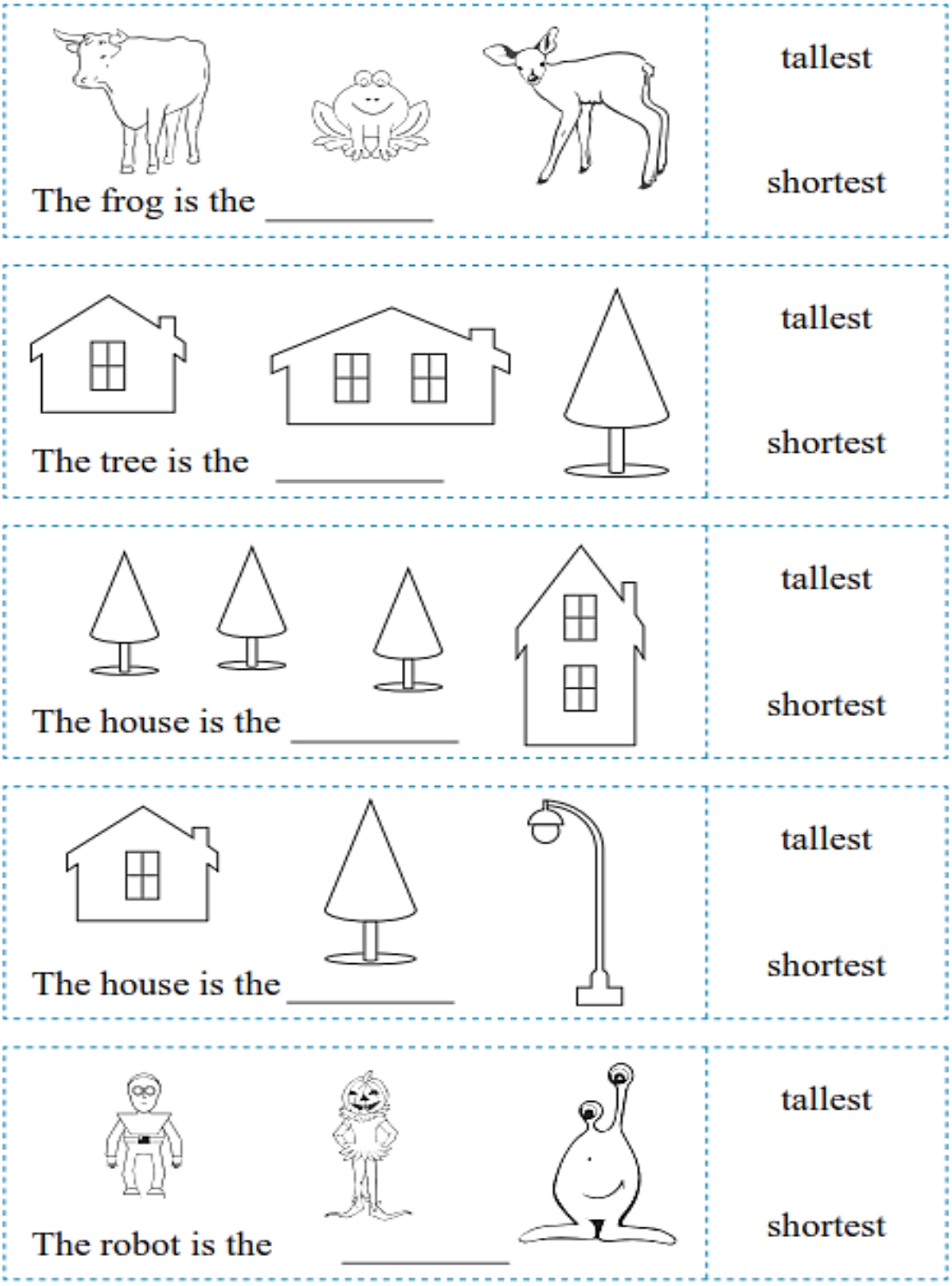

Circle the correct word

Question 3 **[4]**

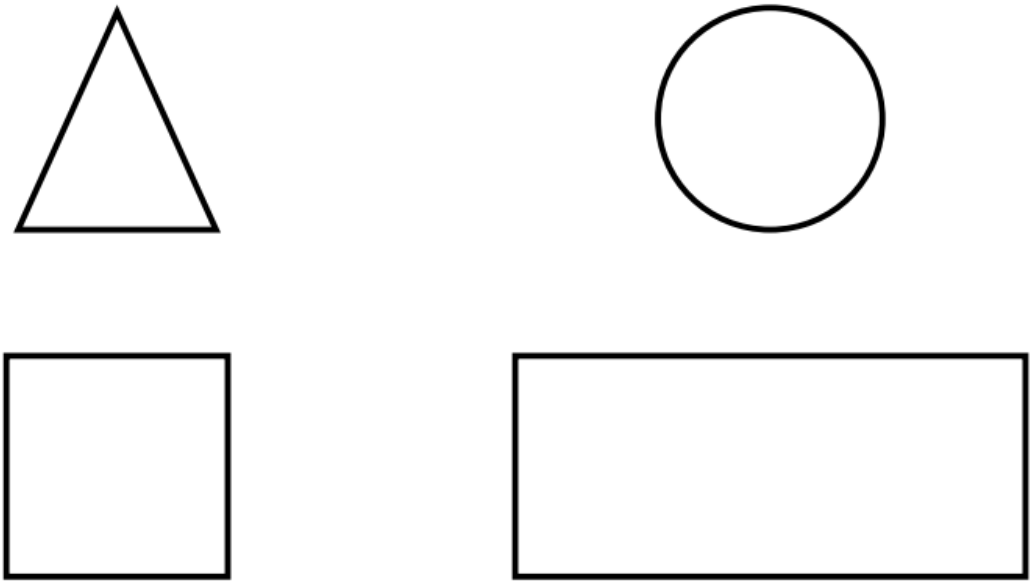

Draw lines to divide these shapes into 2 equal parts.