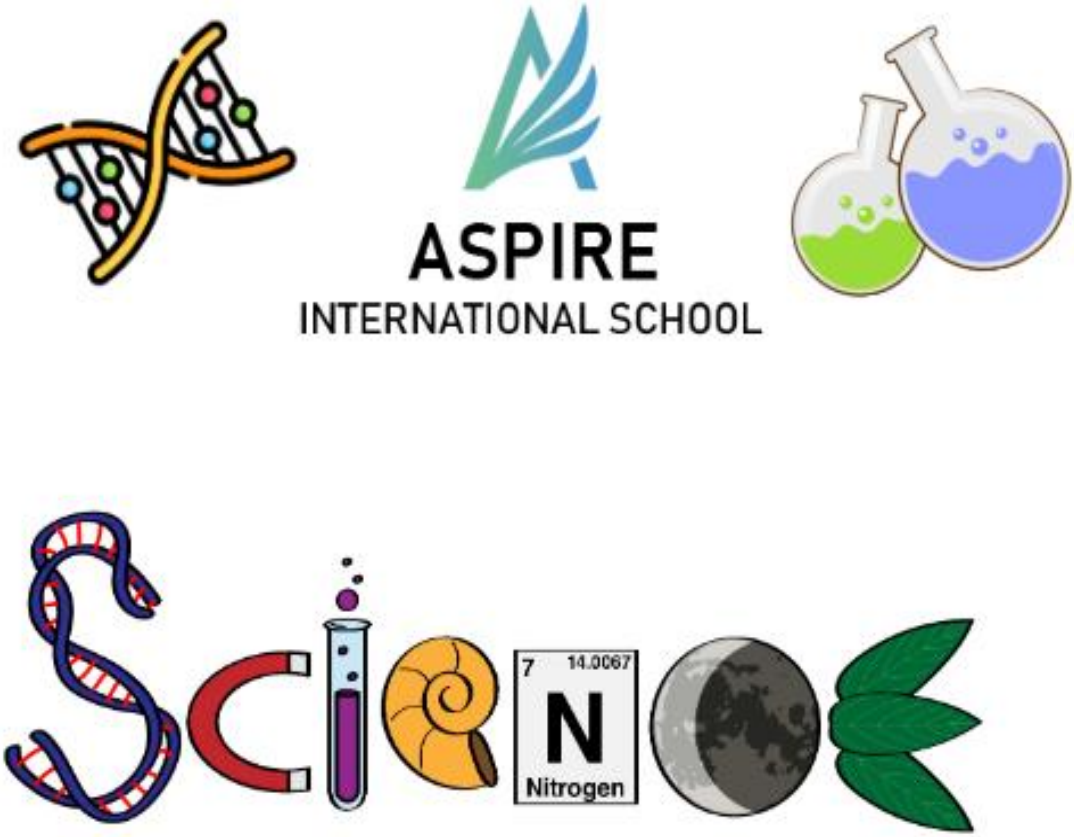

Science Department

2023/2024

Year 1

Term 1, Week 3

Worksheets 3

Name: .....

Class: .....

Needs of a Flower

What does a flower need to grow? Fill in the boxes to show the needs of a flower or plant.

You can paste craft items, paste the picture or word cards, draw or write.

Sun	Water	Nutrients
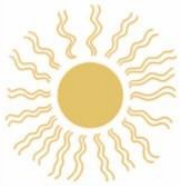	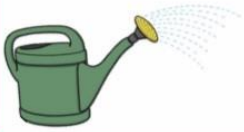	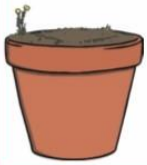

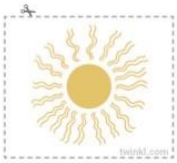

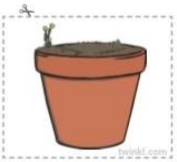

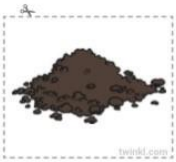

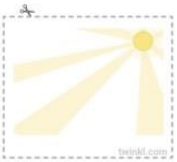

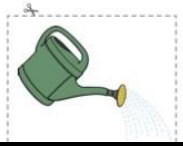

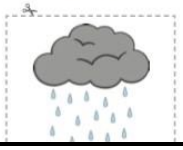

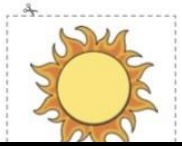

twinkl

visit twinkl.com.au

sun

warmth

light

water

rain

soil

food

Disclaimer: To ensure the safety of the children in your setting, it is your responsibility to assess whether adult supervision or other appropriate safety measures are required when using scissors

Parts of a Plant We Eat

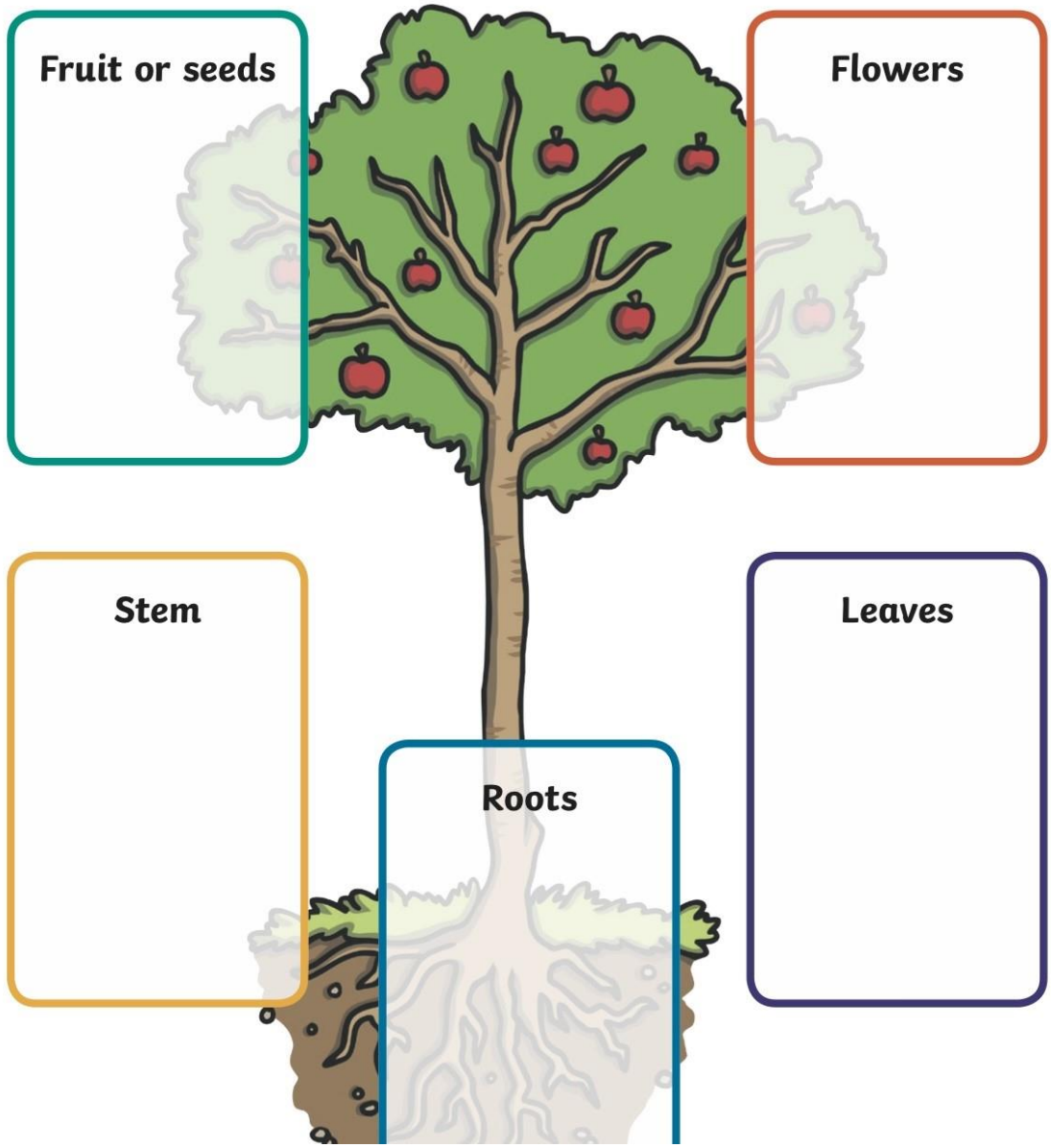

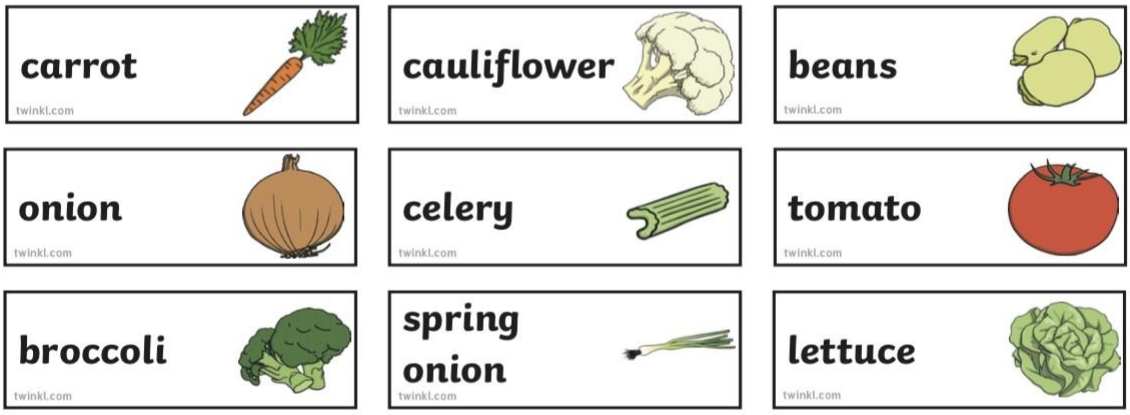

Cut out the pictures and words below. Paste them in their correct plant part box.

carrot
twinkl.com
cauliflower
twinkl.com
beans
twinkl.com
onion
twinkl.com
celery
twinkl.com
tomato
twinkl.com
broccoli
twinkl.com
spring onion
twinkl.com
lettuce
twinkl.com

Plant Growth Prediction

Look at the condition the seed is planted in. Describe how it will grow.

Growing Conditions How the seed will be planted.	**Prediction** How the plant will grow.
The seed will be given water and sunlight.	
The seed will be given water and no sunlight.	
The seed will be given sunlight and no water.	
The seed will not be given water and sunlight.	

twinkl

visit twinkl.com