ASPIRE
INTERNATIONAL SCHOOL

Aspire International School

Name			
Class		Term	1
Year	4	Quiz Number:	2

1- **Here is a part of a sequence. 34, 24, 14,..**

The sequence continues in the same way.

a) Write the next two terms in the sequence?

.....

b) What is the first term in the sequence?

.....

c) What is the term-to-term rule?

.....

$\overline{3}$

2-

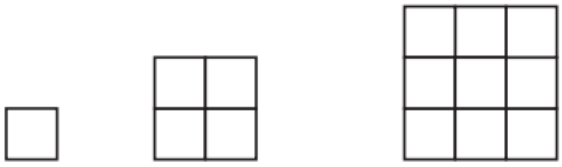

Here is a spatial pattern

a) Draw the next term in the pattern.

b) What number does it represent?

.....

$\overline{2}$

3- Write number **345689** in words

.....

$\overline{1}$

4-

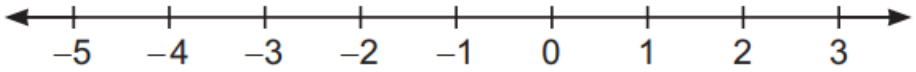

Here is a number line.

Write a number from the number line in the box to complete the statement

–2	>	

1

5- What temperature is 5 degrees warmer than −3 °C?

.....

1

6- What temperature is 4 degrees cooler than 0 °C?

.....

1

7- a) What is the place of the digit **7 in 970 382**?

.....

b) What is the value of the digit **9 in 970 382**?

.....

2

8- write 4 pm in 24hour o'clock

.....

1

9- Here are some number cards.

5403	3245	3154
7345	8201	4032

(a) Write the number with 0 in the hundreds place. .....

(b) Write the number with the largest digit in the thousands place. .....

2

10-Fill in the missing

a) ..... + 45 = 698

b) ..... - 65 = 8 9

c) 8 ☐ + ☐ 2 = 100

d) 67896 = ...+.....+.....+.....+.....

e) 60 months =..... years

5

11- Heidi went to her friend's house.

She arrived at 3.10 p.m. and left at 3.55 p.m.

How long was Heidi at her friend's house?

1

.....

12-

Draw a line to join the equivalent times.

Time in minutes	Time in hours and minutes
	1 hour
100 minutes	1 hour 40 minutes
	2 hours 10 minutes
210 minutes	2 hours 30 minutes
	3 hours 30 minutes

2

13 - what is the difference between -2 and -7?

.....

1

14-

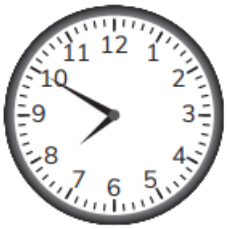

The time shown is in the evening

Write the time in 12-hour format

.....

1

15-

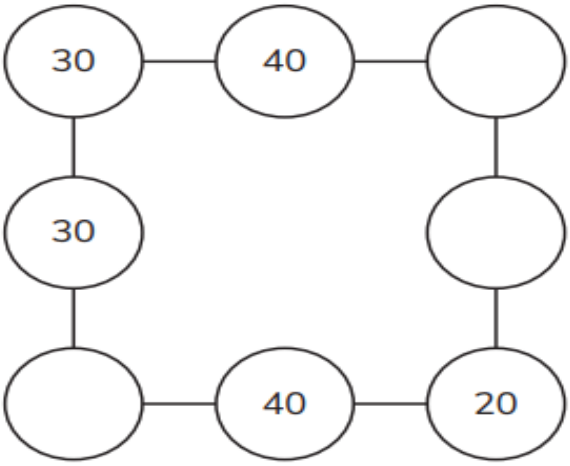

Here is a number square with two missing numbers.

The numbers along each edge must add up to 90.

Write the missing numbers.

3

16 Here are three calculations with answers.

120 ÷ 10 = 12 ☐

56 × 10 = 5600 ☐

50 ÷ 10 = 500 ☐

3

Tick (✓) the calculation with the correct answer.

Good Luck ☺

Total Marks	/ 30

ASPIRE
INTERNATIONAL SCHOOL

Aspire International School

Name			
Class		Term	1
Year	4	Quiz Number:	2

12-**Here is a part of a sequence. 34, 24, 14,..**

The sequence continues in the same way.

d) Write the next two terms in the sequence?

……4 , -6……

e) What is the first term in the sequence?

……34……

f) What is the term-to-term rule?

$\overline{3}$

……subtract 10……

13-

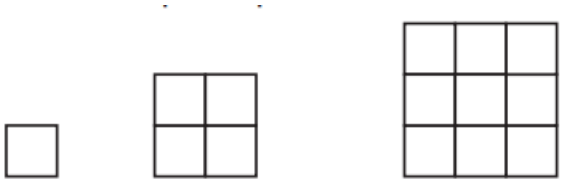

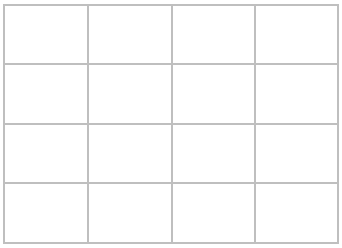

Here is a spatial pattern

c) Draw the next term in the pattern.

d) What number does it represent?

$\overline{2}$

Suare numbers

14- Write number **345 689** in words

$\overline{1}$

Three hundred forty five thousands six hundred eighty nine

15-

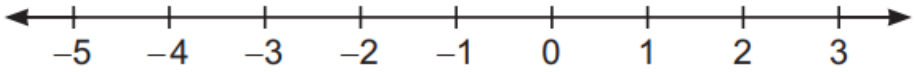

Here is a number line.

Write a number from the number line in the box to complete the statement

$\boxed{-2} > \boxed{}$

-3 or -4 0r -5

$\overline{1}$

16- What temperature is 5 degrees warmer than −3 °C?

……2……

$\overline{1}$

17-What temperature is 4 degrees cooler than 0 °C?

……-4……

$\overline{1}$

18- a) What is the place of the digit **7 in 970 382**?

ten thousands

c) What is the value of the digit **9 in 970 382**?

……900000……

$\overline{2}$

19-write 4 pm in 24hour o'clock

16:00

$\overline{1}$

20- Here are some number cards.

5403	3245	3154
7345	8201	4032

(b) Write the number with 0 in the hundreds place. .....4032.....

(b) Write the number with the largest digit in the thousands place. .....8201.....

2

21-Fill in the missing

f) .....653..... + 45 = 698

g) .....154..... - 65 = 8 9

h) 8 [8] + [1] 2 = 100

i) 67896 = 60000 + 7000 + 800 +90 +6

j) 60 months = 5 years

5

22- Heidi went to her friend's house.

She arrived at 3.10 p.m. and left at 3.55 p.m.

How long was Heidi at her friend's house?

1

……45……

12-

Draw a line to join the equivalent times.

Time in minutes	Time in hours and minutes
	1 hour
100 minutes	1 hour 40 minutes
60 +40	2 hours 10 minutes
210 minutes	2 hours 30 minutes
60 +60+60+30	3 hours 30 minutes

2

13 - what is the difference between -2 and -7?

……5……

1

14-

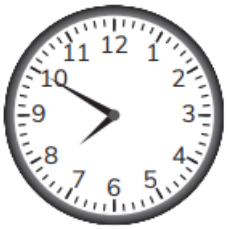

The time shown is in the evening

Write the time in 12-hour format

7: 50 pm

1

15-

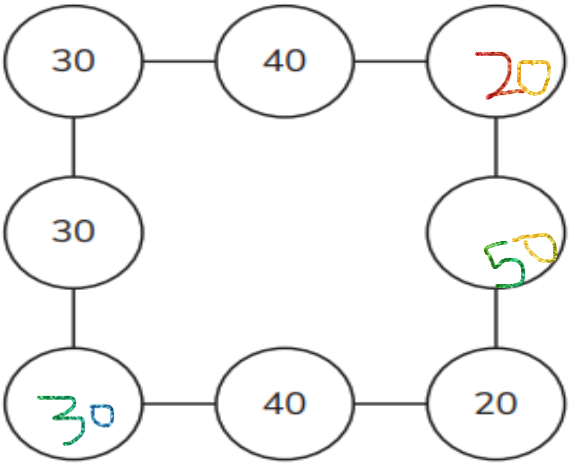

Here is a number square with two missing numbers.

The numbers along each edge must add up to 90.

Write the missing numbers.

3

16 Here are three calculations with answers.

120 ÷ 10 = 12 ☐

56 × 10 = 5600 ☒

50 ÷ 10 = 500 ☒

3

Tick (✓) the calculation with the correct answer.

.

.