# Converting 12- and 24-Hour Times (A)

Name: _____ Date: _____

Convert between 12-hour and 24-hour times.

00:00 –> _____
(12-hour time)

2:13 PM –> _____
(24-hour time)

12:00 PM –> _____
(24-hour time)

19:34 –> _____
(12-hour time)

3:34 PM –> _____
(24-hour time)

20:58 –> _____
(12-hour time)

13:27 –> _____
(12-hour time)

20:25 –> _____
(12-hour time)

06:46 –> _____
(12-hour time)

2:50 PM –> _____
(24-hour time)

# Converting 12- and 24-Hour Times (A) Answers

Name: _____ Date: _____

Convert between 12-hour and 24-hour times.

00:00 –> 12:00 AM
(12-hour time)

2:13 PM –> 14:13
(24-hour time)

12:00 PM –> 12:00
(24-hour time)

19:34 –> 7:34 PM
(12-hour time)

3:34 PM –> 15:34
(24-hour time)

20:58 –> 8:58 PM
(12-hour time)

13:27 –> 1:27 PM
(12-hour time)

20:25 –> 8:25 PM
(12-hour time)

06:46 –> 6:46 AM
(12-hour time)

2:50 PM –> 14:50
(24-hour time)

# Time Worksheet

Write the time below each clock.

1.

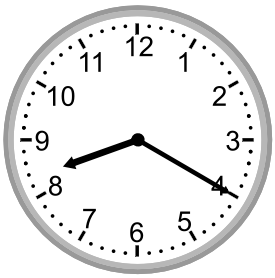

2.

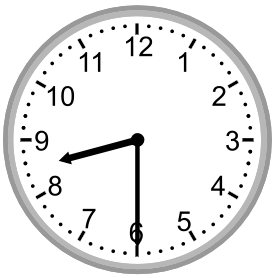

3.

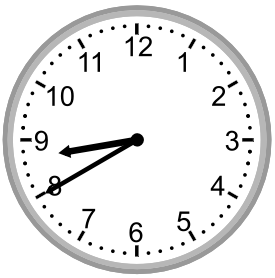

4.

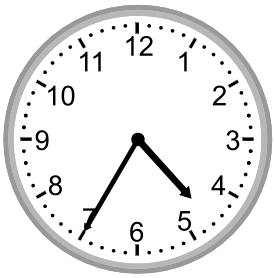

5.

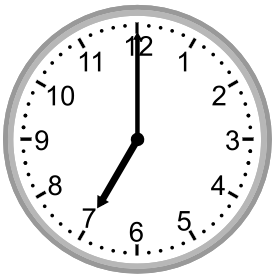

6.

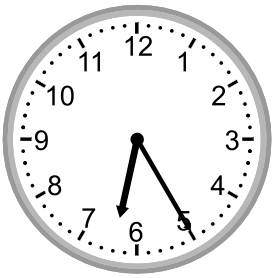

7.

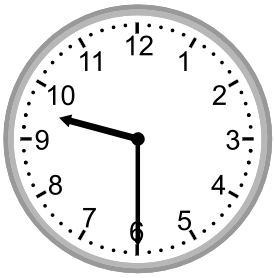

8.

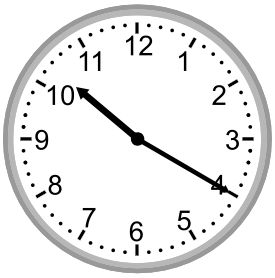

9.

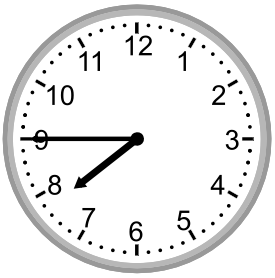

Write the time below each clock.

1.

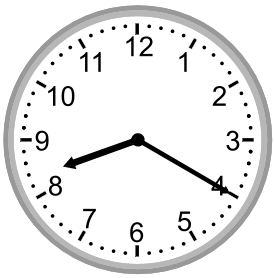

8:20

2.

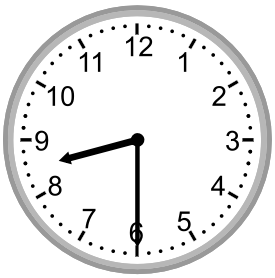

8:30

3.

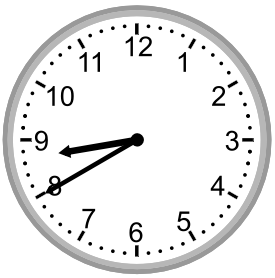

8:40

4.

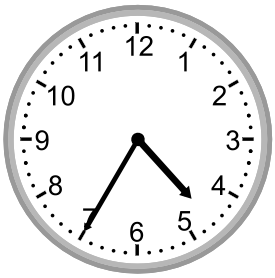

4:35

5.

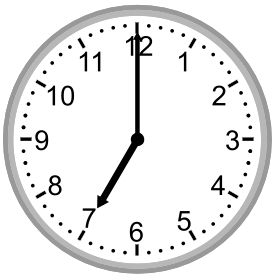

7:00

6.

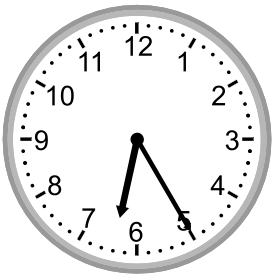

6:25

7.

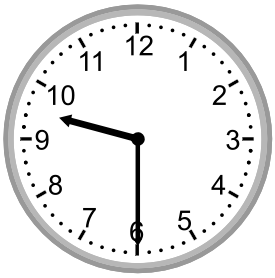

9:30

8.

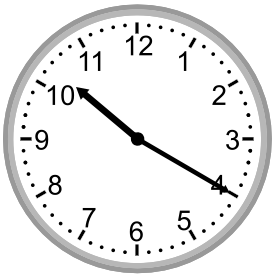

10:20

9.

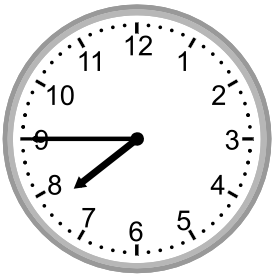

7:45

# Elapsed Time (A)

How much time has elapsed between the first and second time?

| *First Time* | *Second Time* | *Elapsed Time* |
|---|---|---|
| 7:05 PM | 11:55 PM | _____ |
| 12:55 AM | 4:50 AM | _____ |
| 2:25 PM | 5:55 PM | _____ |
| 3:40 AM | 6:10 AM | _____ |
| 6:00 AM | 8:55 AM | _____ |
| 6:35 PM | 8:50 PM | _____ |
| 7:15 AM | 8:55 AM | _____ |
| 9:50 PM | 11:00 PM | _____ |
| 1:35 AM | 3:05 AM | _____ |
| 10:35 AM | 12:50 PM | _____ _____ |

# Elapsed Time (A) Answers

How much time has elapsed between the first and second time?

| *First Time* | *Second Time* | *Elapsed Time* |
|---|---|---|
| 7:05 PM | 11:55 PM | 4 hours, 50 minutes. |
| 12:55 AM | 4:50 AM | 3 hours, 55 minutes. |
| 2:25 PM | 5:55 PM | 3 hours, 30 minutes. |
| 3:40 AM | 6:10 AM | 2 hours, 30 minutes. |
| 6:00 AM | 8:55 AM | 2 hours, 55 minutes. |
| 6:35 PM | 8:50 PM | 2 hours, 15 minutes. |
| 7:15 AM | 8:55 AM | 1 hours, 40 minutes. |
| 9:50 PM | 11:00 PM | 1 hours, 10 minutes. |
| 1:35 AM | 3:05 AM | 1 hours, 30 minutes. |
| 10:35 AM | 12:50 PM | 2 hours, 15 minutes. |

Date

Work out the elapsed time between the times on the two clocks.

| | | | |
|---|---|---|---|
| 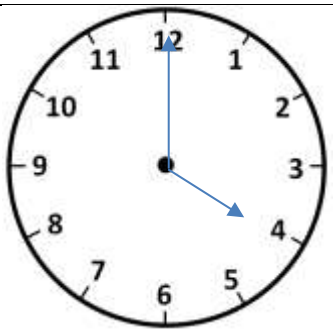 | TO | 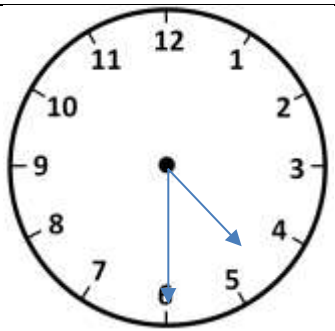 | _____ minutes |
| 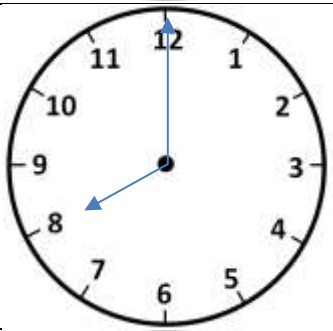 | TO | 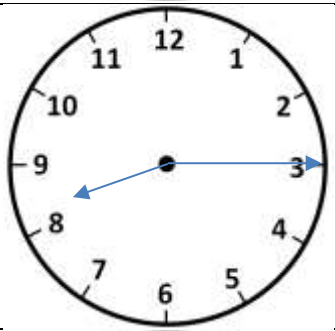 | _____ minutes |
| 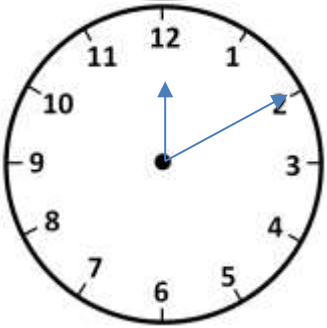 | TO | 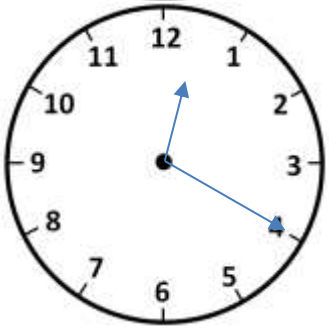 | _____ minutes |
| 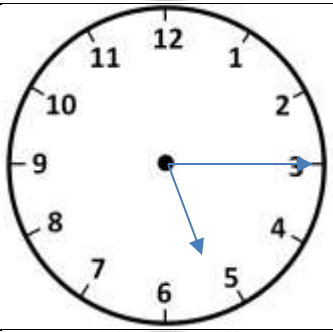 | TO | 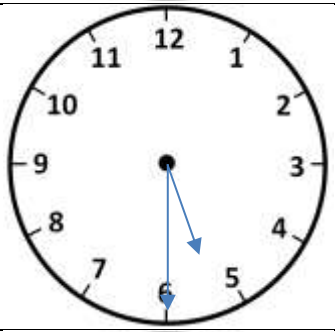 | _____ minutes |
| 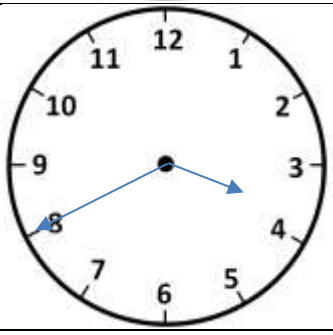 | TO | 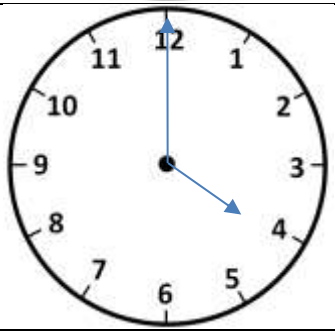 | _____ minutes |

Name Date

| | | | |
|---|---|---|---|
| 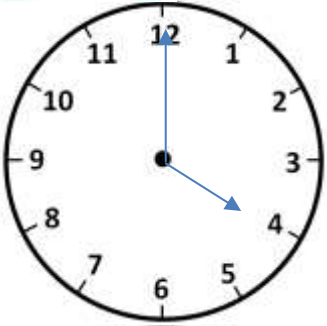 | TO | 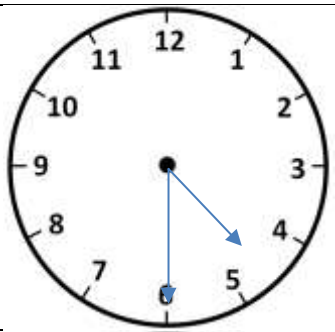 | 30 minutes |
| 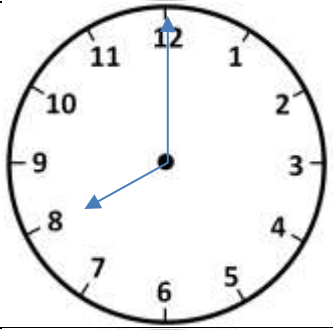 | TO | 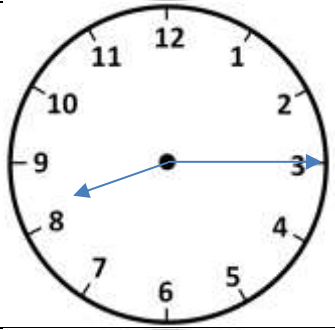 | 15 minutes |
| 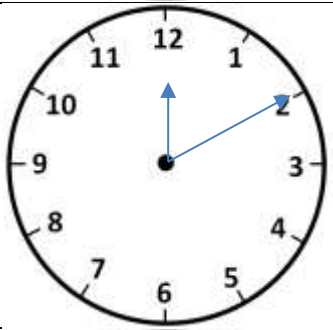 | TO | 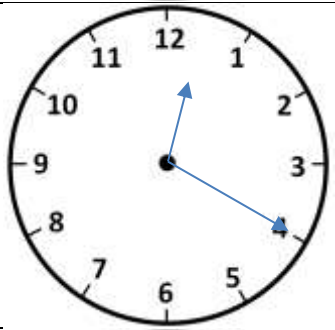 | 10 minutes |
| 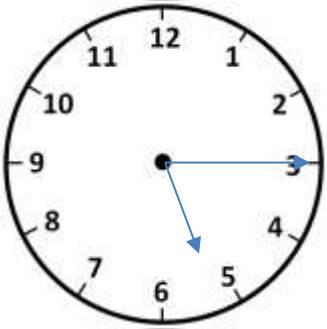 | TO | 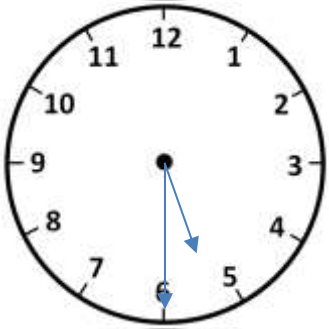 | 15 minutes |
| 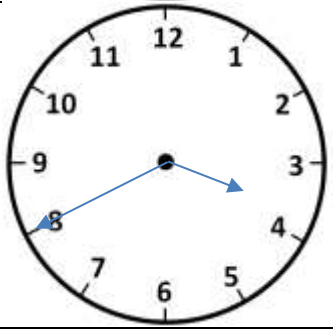 | TO | 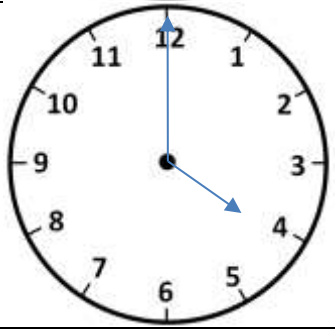 | 20 minutes |

Date

Work out the elapsed time between the times on the two clocks.

| | | | |
|---|---|---|---|
| 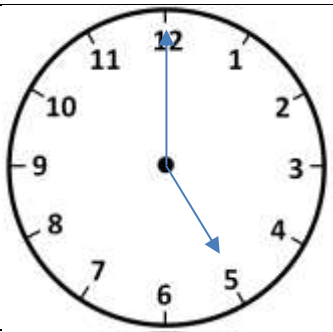 | TO | 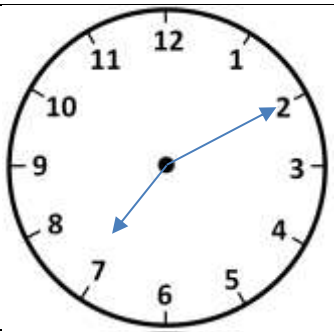 | ___ hours _____ minutes |
| 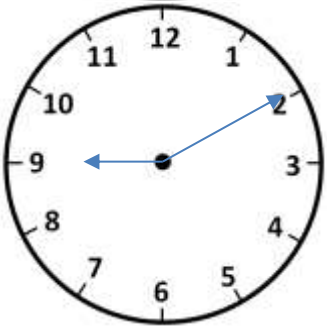 | TO | 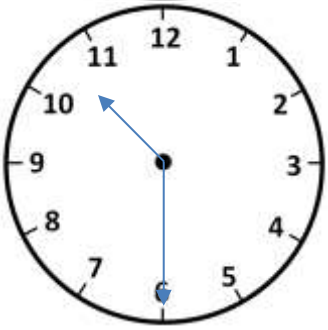 | ___ hours _____ minutes |
| 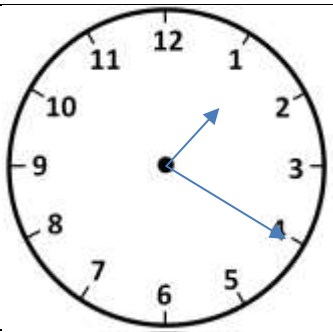 | TO | 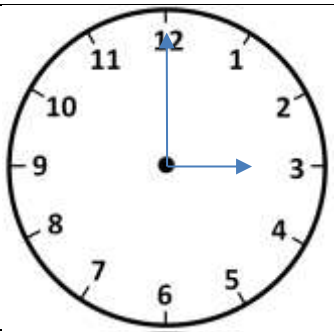 | ___ hours _____ minutes |
| 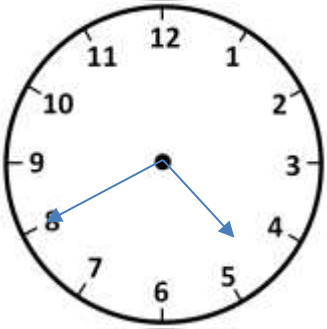 | TO | 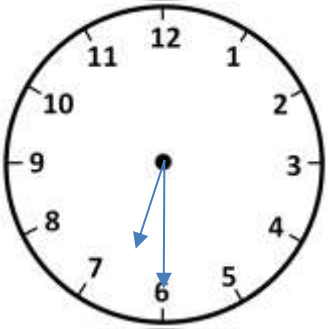 | ___ hours _____ minutes |
| 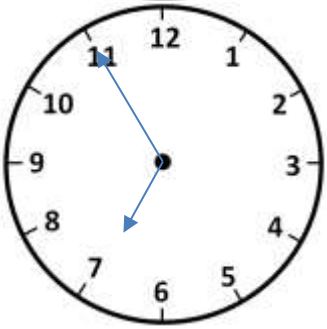 | TO | 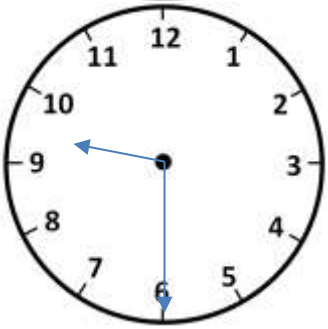 | ___ hours _____ minutes |

Name Date

| | | | |
|---|---|---|---|
| 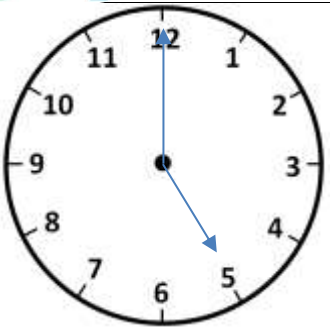 | TO | 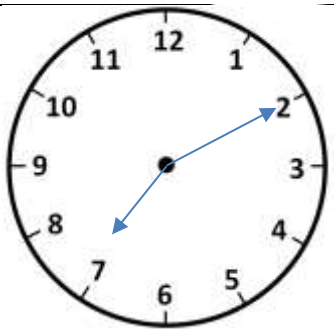 | 2 hours 10 minutes |
| 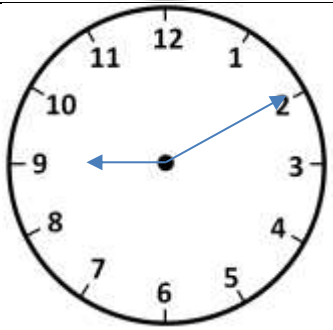 | TO | 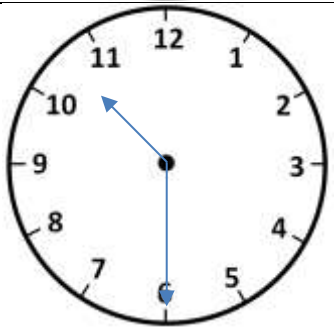 | 1 hours 20 minutes |
| 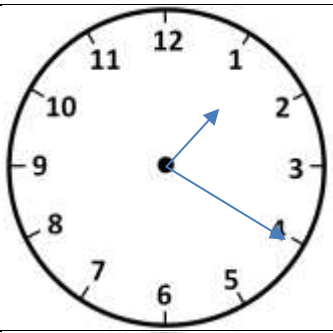 | TO | 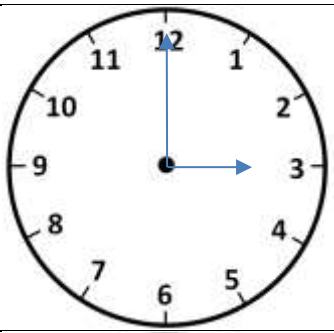 | 1 hours 40 minutes |
| 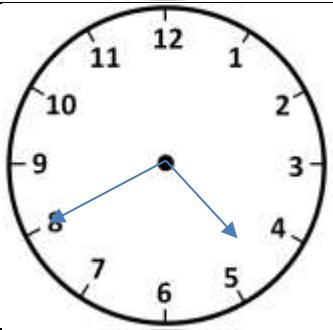 | TO | 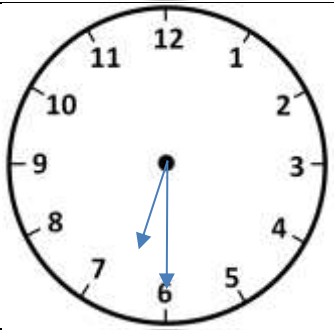 | 1 hours 50 minutes |
| 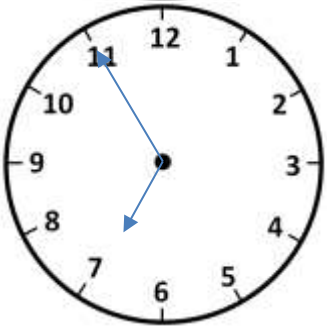 | TO | 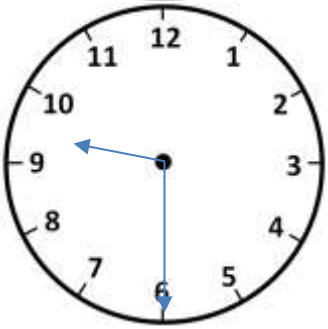 | 2 hours 35 minutes |