We are working with Cambridge Assessment International Education towards endorsement of this title

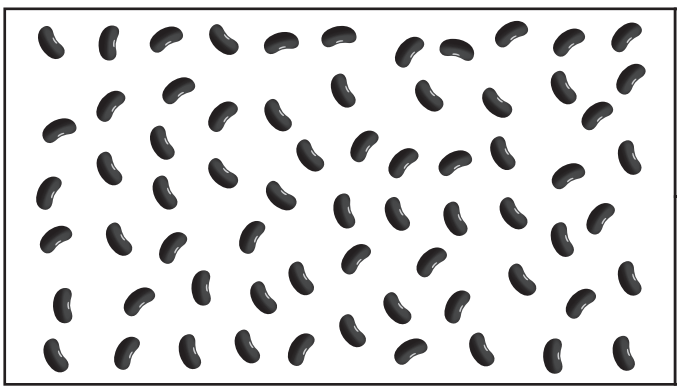

9 How many beans are in the collection?

Estimate then count to check.

Estimate			
10	20	50	100
Count			

Compare your estimate and count with another person's.
Do you both agree?

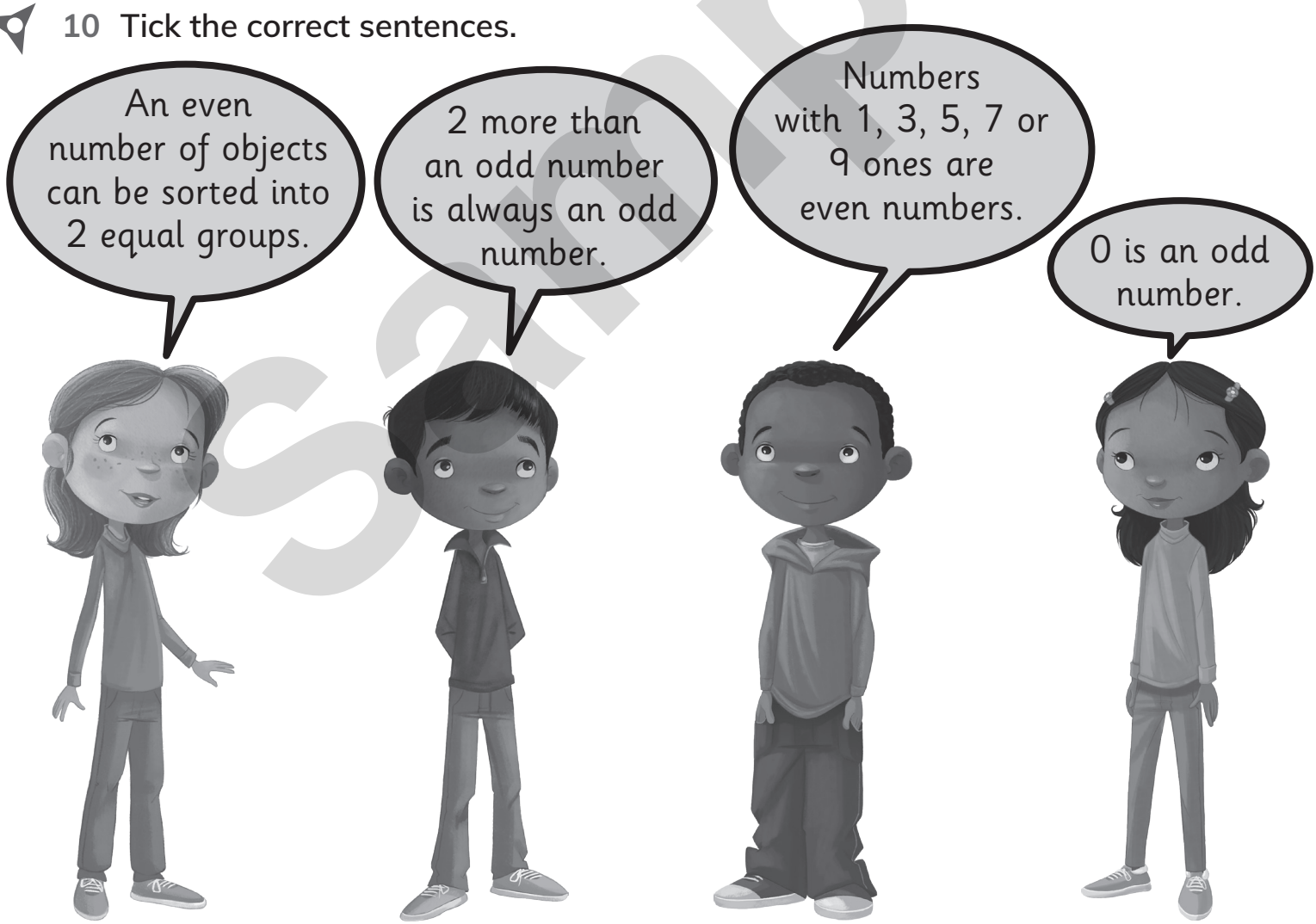

10 Tick the correct sentences.

Sample

Original material © Cambridge University Press 2021. This material is not final and is subject to further changes prior to publication

We are working with Cambridge Assessment International Education towards endorsement of this title

Challenge

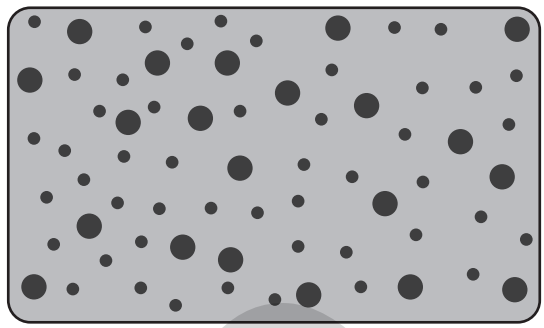

11 How many large spots are in the box?

How many small spots are in the box?

Estimate, then use the two boxes below to help you count the large spots and then the small spots.

Tip

You could count in twos, fives or tens to find the total.

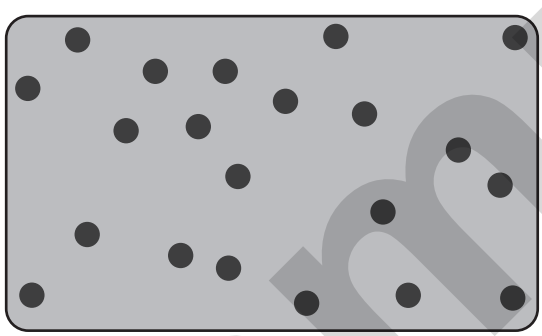

Estimate			
10	20	50	100
Count			

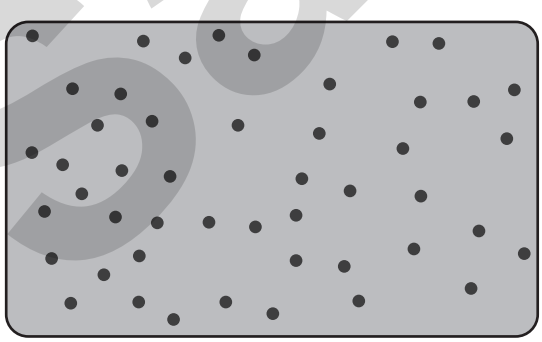

Estimate			
10	20	50	100
Count			

Compare your estimate and count with another person's.
Do you both agree?

Original material © Cambridge University Press 2021. This material is not final and is subject to further changes prior to publication

Sample